Math worksheet on *'Balance Shapes - 2 Beams, Simple Ratio (Level 2)'*. Part of a broader unit on *'Algebra Basic Concepts - Practice'*

Learn online: app.mobius.academy/math/units/algebra_basic_concepts_practice/

1

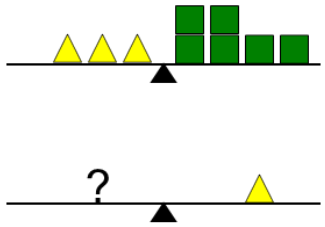

Which shapes will balance the bottom scale?

a

b

c
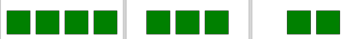

d
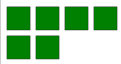

e

2 Which shapes will balance the bottom scale?

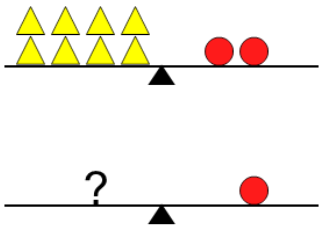

a
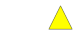

b
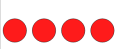

c
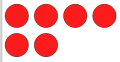

d
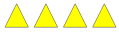

e
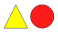

3

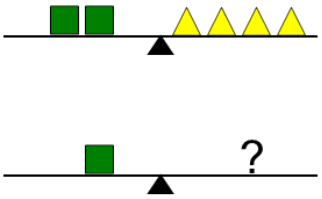

Which shapes will balance the bottom scale?

a

b
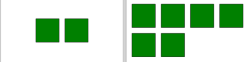

c

d

e
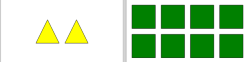

4 Which shapes will balance the bottom scale?

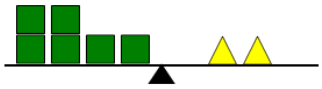

a
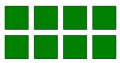

b
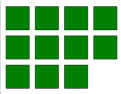

c
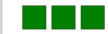

d
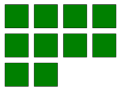

e
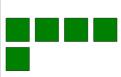

5 Which shapes will balance the bottom scale?

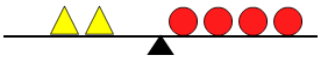

a
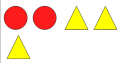

b

c
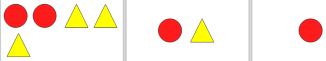

d

e
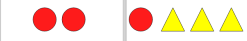

6 Which shapes will balance the bottom scale?

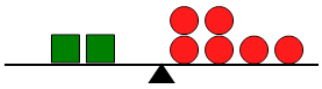

a
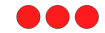

b
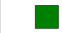

c
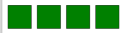

d
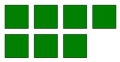

e
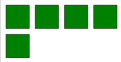

7

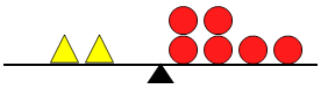

Which shapes will balance the bottom scale?

a

b
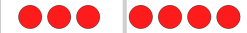

c

d

e
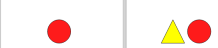