Math worksheet on *'Balance Shapes - 2 Beams, Simple Ratio (Level 3)'*. Part of a broader unit on *'Algebra Basic Concepts - Intro'*

Learn online: app.mobius.academy/math/units/algebra_basic_concepts_intro/

1

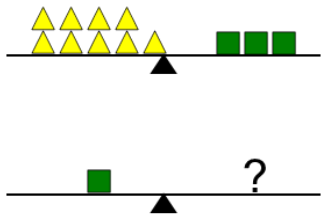

Which shapes will balance the bottom scale?

a 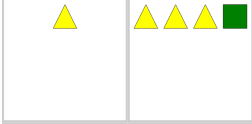

b

c 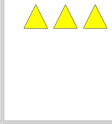

d 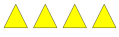

2

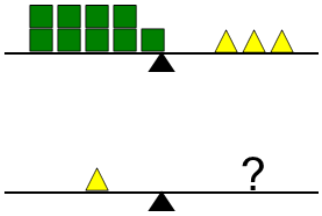

Which shapes will balance the bottom scale?

a 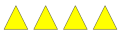

b 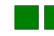

c 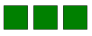

d 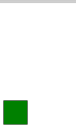

e 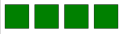

3

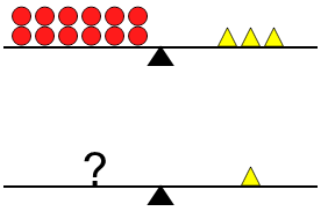

Which shapes will balance the bottom scale?

a 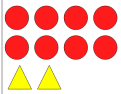

b 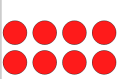

c 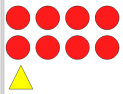

d 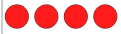

e 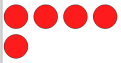

4

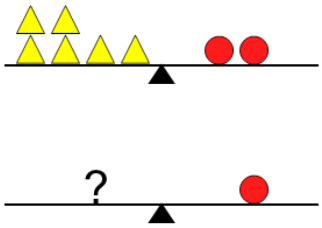

Which shapes will balance the bottom scale?

a 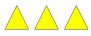

b 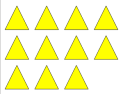

c 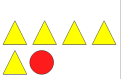

d 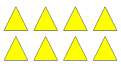

e 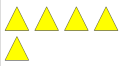

5

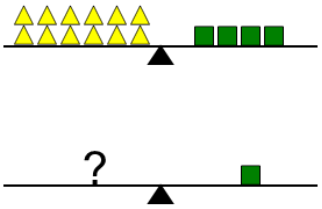

Which shapes will balance the bottom scale?

a 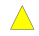

b 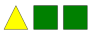

c 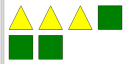

d

e 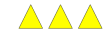

6

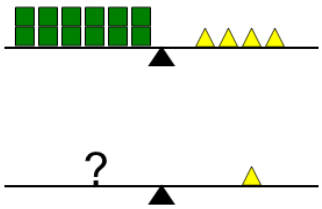

Which shapes will balance the bottom scale?

a 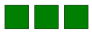

b 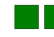

c 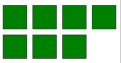

d 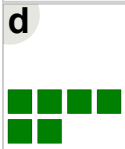

e 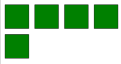

7

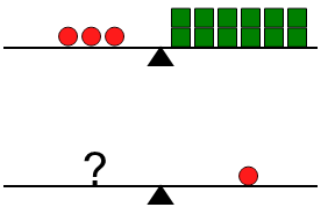

Which shapes will balance the bottom scale?

a

b

c

d

e