mobius

Math worksheet on *'Balance Shapes - 3 Beams, Simple Substitution (Level 1)'*. Part of a broader unit on *'Algebra Basic Concepts - Intro'*

Learn online: app.mobius.academy/math/units/algebra_basic_concepts_intro/

1 Which shapes will balance the bottom scale?

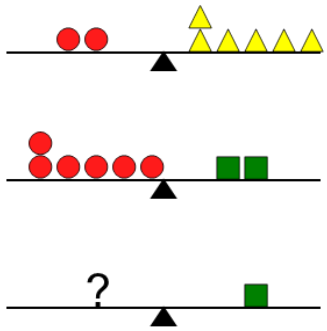

a

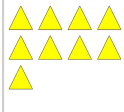

b

c

d

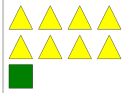

e

2 Which shapes will balance the bottom scale?

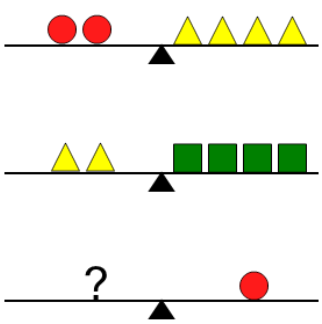

a

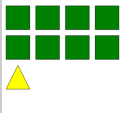

b

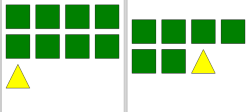

c

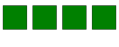

d

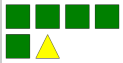

e

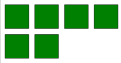

3 Which shapes will balance the bottom scale?

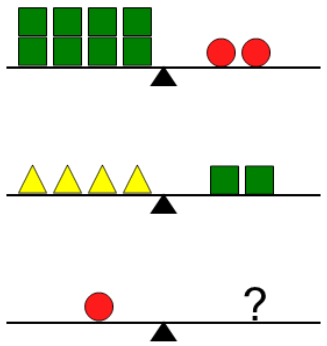

a

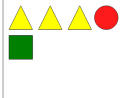

b

c

d

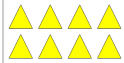

e

4

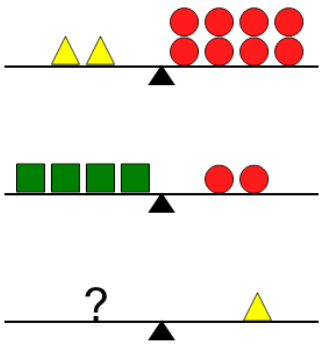

Which shapes will balance the bottom scale?

a

b

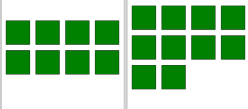

c

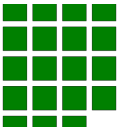

d

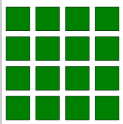

e

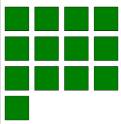

5 Which shapes will balance the bottom scale?

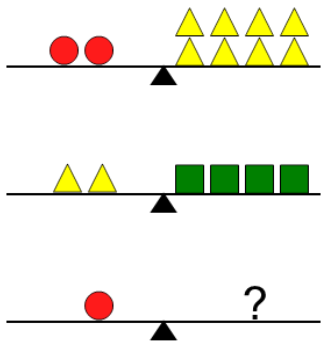

a

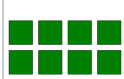

b

c

d

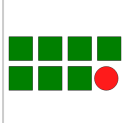

e

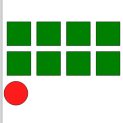

6

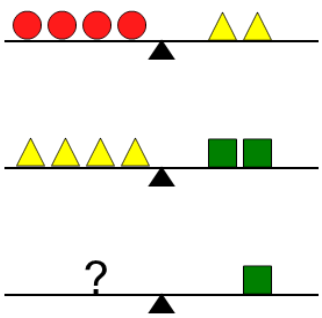

Which shapes will balance the bottom scale?

a

b

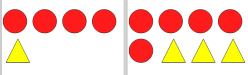

c

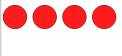

d

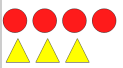

e

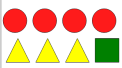

7 Which shapes will balance the bottom scale?

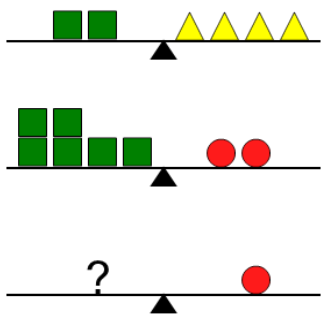

a

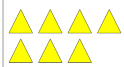

b

c

d

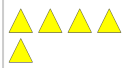

©Mobius Math Club