Math worksheet on *'Balance Shapes - 3 Beams, Substitution and Subtraction, Simple Answer (Level 3)'*. Part of a broader unit on *'Algebra Basic Concepts - Practice'*

Learn online: app.mobius.academy/math/units/algebra_basic_concepts_practice/

1

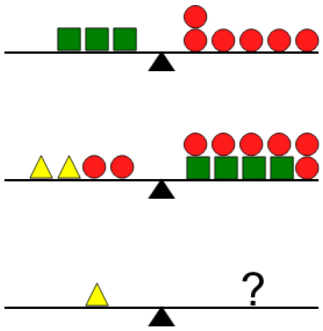

Which shapes will balance the bottom scale?

a

b

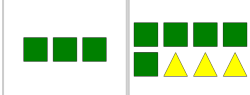

c

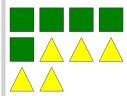

d

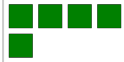

e

2 Which shapes will balance the bottom scale?

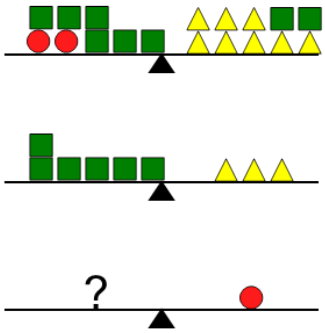

a

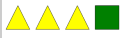

b

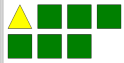

c

d

e

3

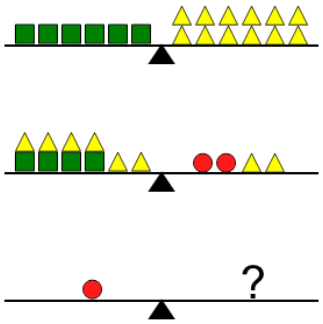

Which shapes will balance the bottom scale?

a

b

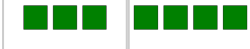

c

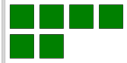

d

e

4 Which shapes will balance the bottom scale?

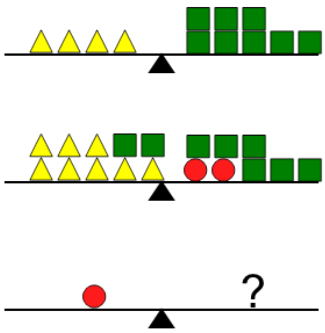

a

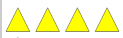

b

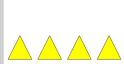

c

d

e

5

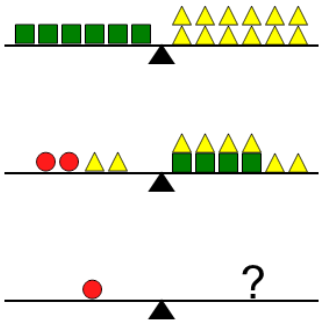

Which shapes will balance the bottom scale?

a

b

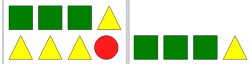

c

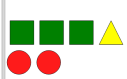

d

e

6 Which shapes will balance the bottom scale?

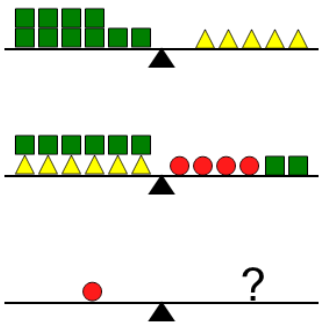

a

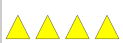

b

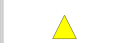

c

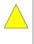

d

e

7

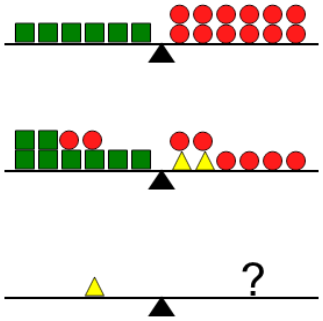

Which shapes will balance the bottom scale?

a

b

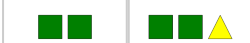

c

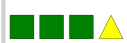

d

e

©Mobius Math Club