Math worksheet on *'Angles - Acute, Obtuse, Right or Straight - First Time (Level 1)'*. Part of a broader unit on *'Geometry - Shape Classification (2D) - Advanced'*

Learn online:

app.mobius.academy/math/units/geometry_shapes_2d_classifying_advanced/

1

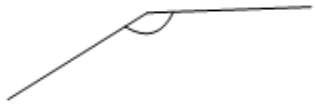

In geometry, what's the name for an angle that's more than 90°

a Obtuse

b Octopus

2

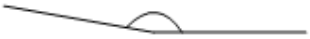

In geometry, what's the name for an angle that's more than 90°

a Opportunity

b Obtuse

3

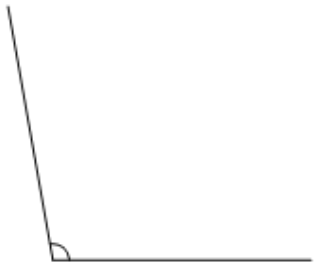

In geometry, what's the name for an angle that's more than 90°

a Orangutan

b Obtuse

4

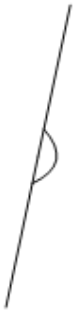

In geometry, what's the name for an angle that's equal to 180°

a Straight

b Sophomore

5

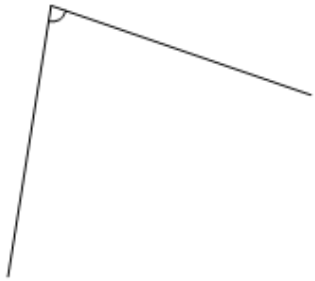

In geometry, what's the name for an angle that's less than 90°

a Acropolis

b Acute

6

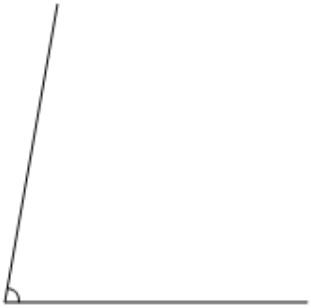

In geometry, what's the name for an angle that's less than 90°

a Ardvark

b Acute

7

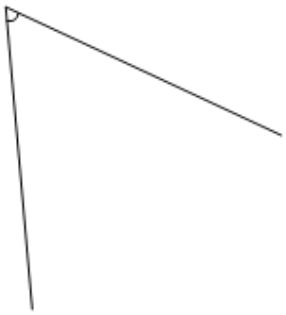

In geometry, what's the name for an angle that's less than 90°

a Ardvark

b Acute

©Mobius Math Club