mobius

Math worksheet on *'Angles - Acute, Obtuse, Right or Straight (Level 1)'*. Part of a broader unit on *'Geometry - Shape Classification (2D) - Advanced'*

Learn online:

app.mobius.academy/math/units/geometry_shapes_2d_classifying_advanced/

1

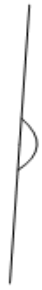

Name the type of angle

a obtuse	**b** straight
c right	**d** acute

2

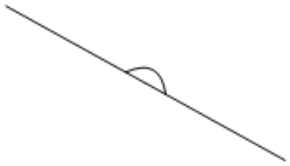

Name the type of angle

a right	**b** obtuse
c acute	**d** straight

3

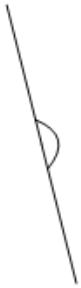

Name the type of angle

a obtuse	**b** right
c straight	**d** acute

4

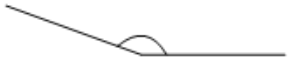

Name the type of angle

a straight	**b** obtuse
c acute	**d** right

5

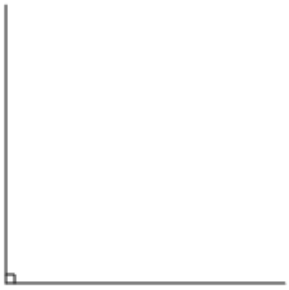

Name the type of angle

a right	**b** obtuse
c straight	**d** acute

6

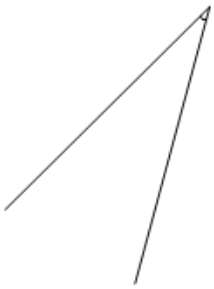

Name the type of angle

a straight	**b** acute
c right	**d** obtuse

7

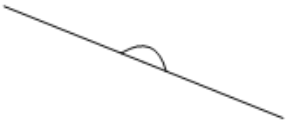

Name the type of angle

a right	**b** straight
c obtuse	**d** acute

©Mobius Math Club