Math worksheet on *'Comparing Angle Measurements and Diagrams (Level 1)'*. Part of a broader unit on *'Geometry - Angle Basics'*

Learn online: app.mobius.academy/math/units/geometry_angle_basics/

1

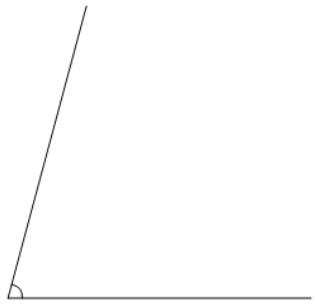

Is the displayed angle less than or greater than 90º

a Less than 90º

b Greater than 90º

2

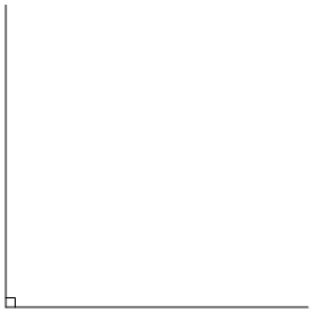

Is the displayed angle less than or greater than 60º

a Less than 60º

b Greater than 60º

3

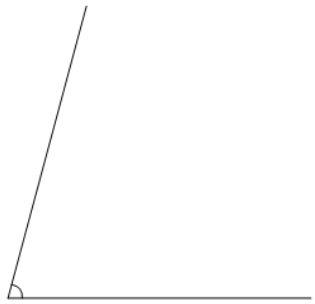

Is the displayed angle less than or greater than 105º

a Less than 105º

b Greater than 105º

4

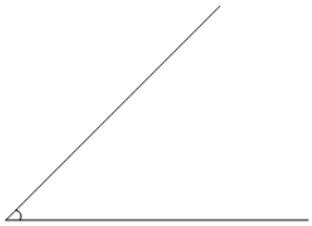

Is the displayed angle less than or greater than 75º

a Less than 75º

b Greater than 75º

5

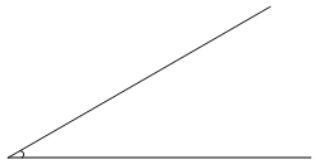

Is the displayed angle less than or greater than 90º

a Less than 90º

b Greater than 90º

6

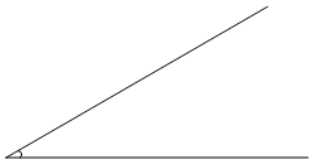

Is the displayed angle less than or greater than 60º

a Less than 60º

b Greater than 60º

7

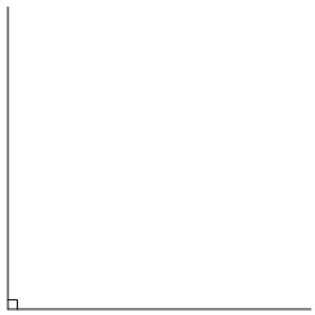

Is the displayed angle less than or greater than 120º

a Less than 120º

b Greater than 120º

©Mobius Math Club