mobius

Math worksheet on *'Comparing Angle Measurements and Diagrams (Level 3)'*. Part of a broader unit on *'Geometry - Angle Basics'*

Learn online: app.mobius.academy/math/units/geometry_angle_basics/

1

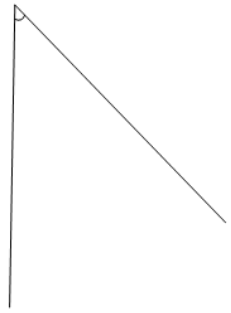

Is the displayed angle less than or greater than 75º

a Less than 75º

b Greater than 75º

2

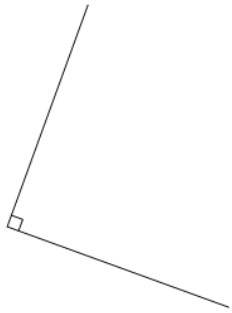

Is the displayed angle less than or greater than 120º

a Less than 120º

b Greater than 120º

3

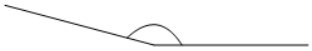

Is the displayed angle less than or greater than 90º

a Less than 90º

b Greater than 90º

4

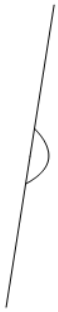

Is the displayed angle less than or greater than 150º

a Less than 150º

b Greater than 150º

5

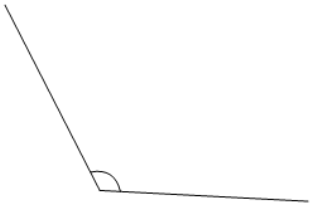

Is the displayed angle less than or greater than 90º

a Less than 90º

b Greater than 90º

6

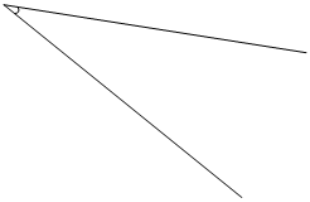

Is the displayed angle less than or greater than 90º

a Less than 90º

b Greater than 90º

7

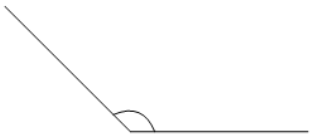

Is the displayed angle less than or greater than 165º

a Less than 165º

b Greater than 165º