Mobius Math Academy Name:_____

Math worksheet on *'Angles - Estimating - Reversed (Level 2)'*. Part of a broader unit on *'Geometry - Angles and Transformations - Intro'*

Learn online:

app.mobius.academy/math/units/geometry_angles_and_transformations/

1

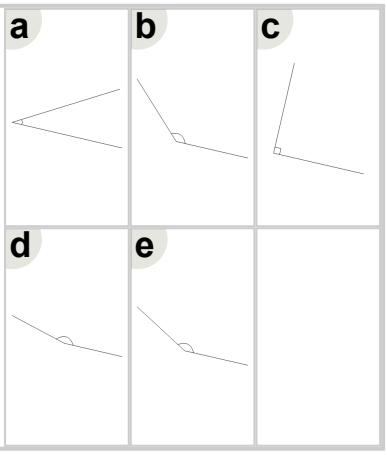

Find the angle that is closest to the given number of degrees

90º

2

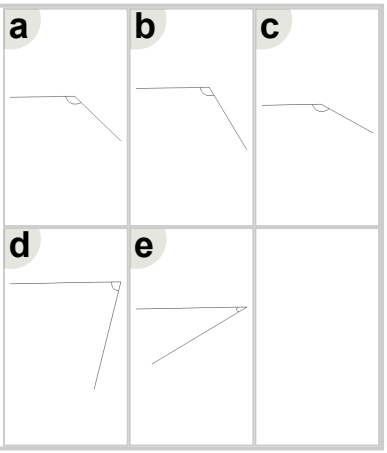

Find the angle that is closest to the given number of degrees

75º

3

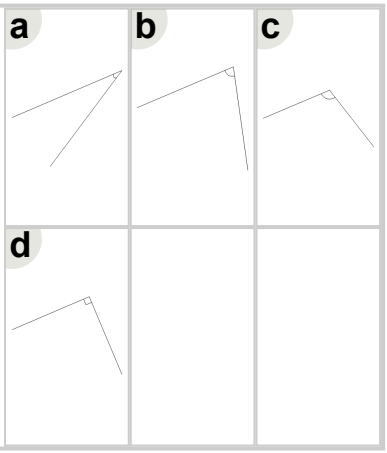

Find the angle that is closest to the given number of degrees

30º

4

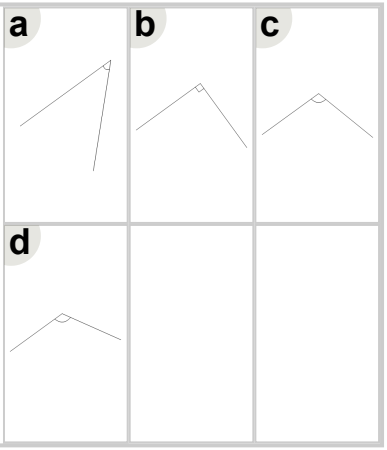

Find the angle that is closest to the given number of degrees

45º

5

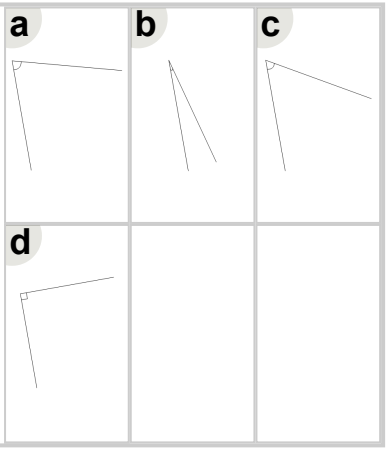

Find the angle that is closest to the given number of degrees

15º

6

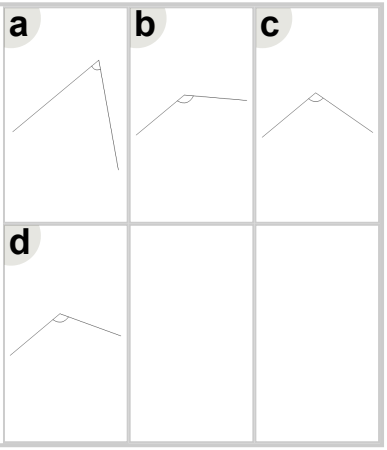

Find the angle that is closest to the given number of degrees

60º

©Mobius Academy Math learning portal. Enrichment classes. Tutoring. Math games to engage kids. (mobius.academy)