Math worksheet on *'Angles - Estimating (true/false) (Level 1)'*. Part of a broader unit on *'Geometry - Angle Basics'*

Learn online: app.mobius.academy/math/units/geometry_angle_basics/

1

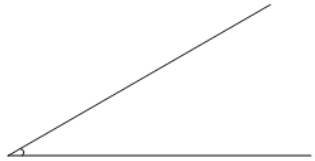

Is the displayed angle equal to 30º?

- **a** It is not 30º
- **b** It is 30º

2

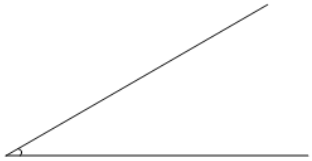

Is the displayed angle equal to 30º?

- **a** It is 30º
- **b** It is not 30º

3

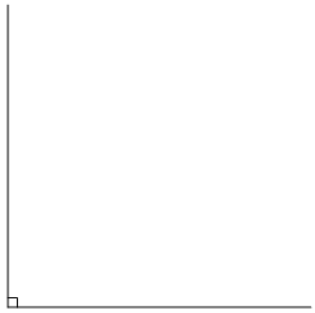

Is the displayed angle equal to 45º?

- **a** It is not 45º
- **b** It is 45º

4

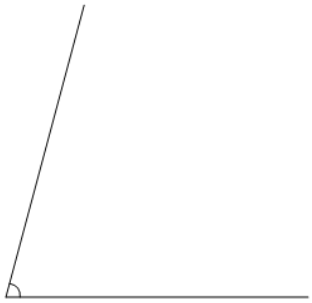

Is the displayed angle equal to 75º?

- **a** It is not 75º
- **b** It is 75º

5

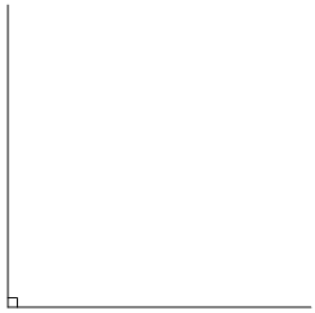

Is the displayed angle equal to 30º?

- **a** It is not 30º
- **b** It is 30º

6

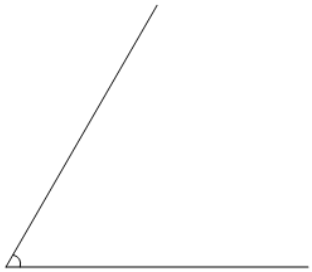

Is the displayed angle equal to 105º?

- **a** It is 105º
- **b** It is not 105º

7

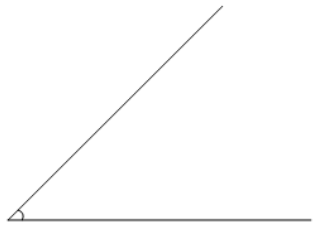

Is the displayed angle equal to 30º?

- **a** It is not 30º
- **b** It is 30º