mobius

Math worksheet on *'Angles - Estimating (true/false) (Level 3)'*. Part of a broader unit on *'Geometry - Angle Basics'*

Learn online: app.mobius.academy/math/units/geometry_angle_basics/

1

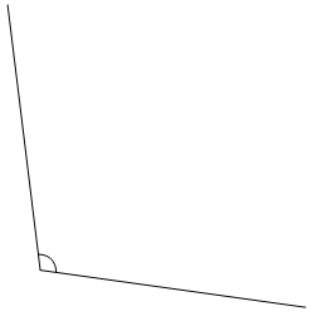

Is the displayed angle equal to 105º?

a It is not 105º

b It is 105º

2

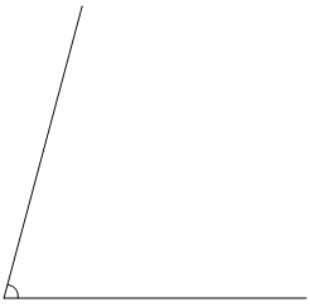

Is the displayed angle equal to 45º?

a It is 45º

b It is not 45º

3

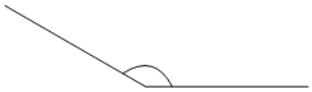

Is the displayed angle equal to 150º?

a It is 150º

b It is not 150º

4

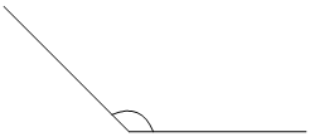

Is the displayed angle equal to 135º?

a It is not 135º

b It is 135º

5

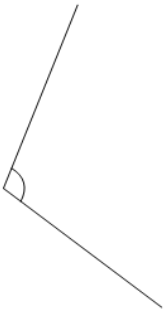

Is the displayed angle equal to 105º?

a It is 105º

b It is not 105º

6

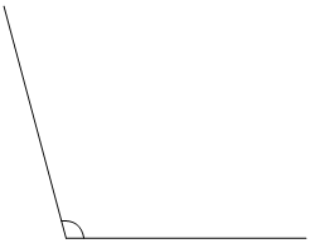

Is the displayed angle equal to 105º?

a It is not 105º

b It is 105º

7

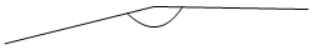

Is the displayed angle equal to 30º?

a It is 30º

b It is not 30º