mobius

Math worksheet on *'Is Angle Acute, Obtuse, Right, or Straight (one option) (Level 2)'*. Part of a broader unit on *'Geometry - Angle Basics'*

Learn online: app.mobius.academy/math/units/geometry_angle_basics/

1

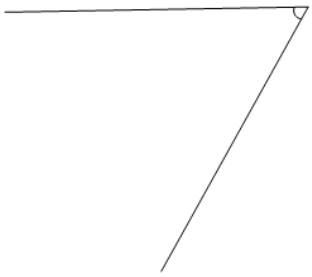

Is the following angle 'Right' (equal to 90º)

- **a** Is not a Right angle
- **b** Is a Right angle

2

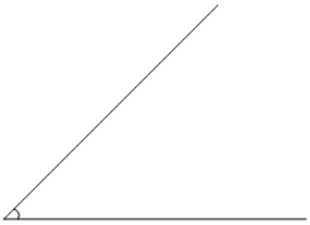

Is the following angle 'Right' (equal to 90º)

- **a** Is a Right angle
- **b** Is not a Right angle

3

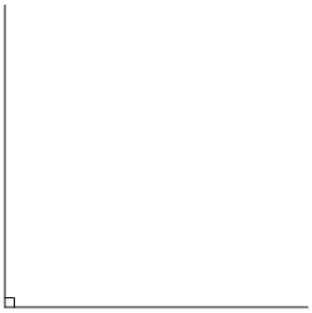

Is the following angle 'Straight' (equal to 180º)

- **a** Is not a Straight angle
- **b** Is a Straight angle

4

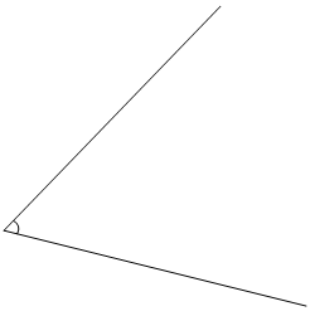

Is the following angle 'Acute' (less than 90º)

- **a** Is not an Acute angle
- **b** Is an Acute angle

5

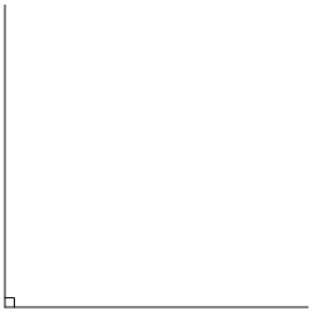

Is the following angle 'Right' (equal to 90º)

- **a** Is not a Right angle
- **b** Is a Right angle

6

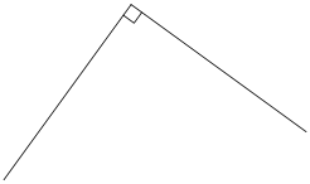

Is the following angle 'Acute' (less than 90º)

- **a** Is not an Acute angle
- **b** Is an Acute angle

7

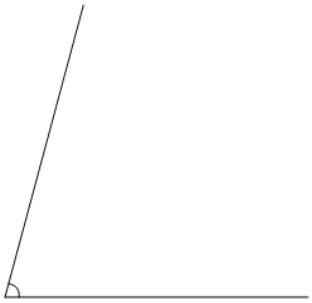

Is the following angle 'Right' (equal to 90º)

- **a** Is a Right angle
- **b** Is not a Right angle

©Mobius Math Club