Math worksheet on *'Area of a Shape on a Grid - Largest Area, Rectangle Shape (Level 2)'*. Part of a broader unit on *'Area Intro'*

Learn online: app.mobius.academy/math/units/area_intro/

1

Which shape on the 1x1 grid has the largest area?

a

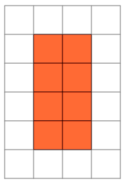

b

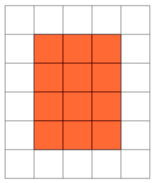

2

Which shape on the 1x1 grid has the largest area?

a

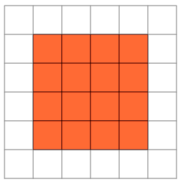

b

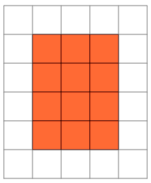

3

Which shape on the 1x1 grid has the largest area?

a

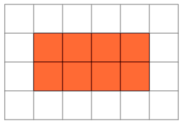

b

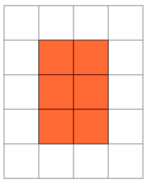

4

Which shape on the 1x1 grid has the largest area?

a

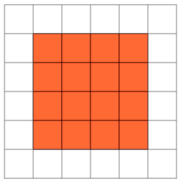

b

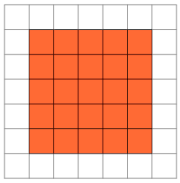

5

Which shape on the 1x1 grid has the largest area?

a

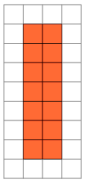

b

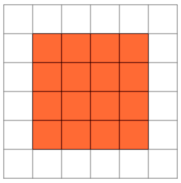

6

Which shape on the 1x1 grid has the largest area?

a

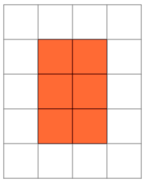

b

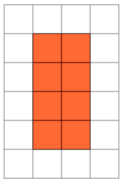

7

Which shape on the 1x1 grid has the largest area?

a

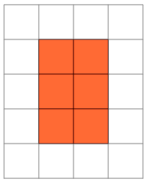

b

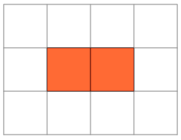

©Mobius Math Club