Mobius Math Academy Name:_____

Math worksheet on *'Base 10 Blocks - Counting - Number to Picture, Tens and Ones (Level 1)'*. Part of a broader unit on *'Ten Groups - Counting'*

Learn online: app.mobius.academy/math/units/ten_groups_counting_intro/

1 Which picture shows this many blocks?

14

a
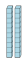
b
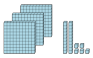
c
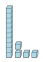
d
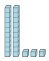
e
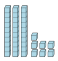
f
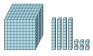

2 Which picture shows this many blocks?

12

a

b
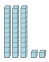
c
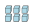
d
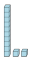
e
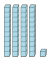
f
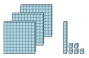

3 Which picture shows this many blocks?

24

a
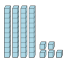
b
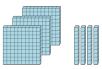
c
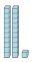
d
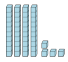
e
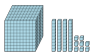
f
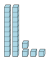

4 Which picture shows this many blocks?

21

a
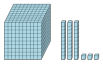
b
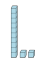
c
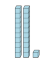
d
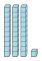
e
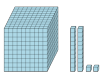

5 Which picture shows this many blocks?

34

a
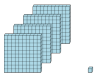
b
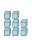
c
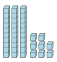
d
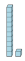
e
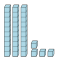
f
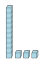

6 Which picture shows this many blocks?

22

a
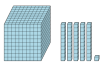
b
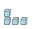
c
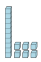
d
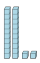

7 Which picture shows this many blocks?

32

a
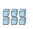
b

c
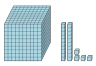
d
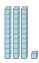
e
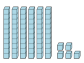
f
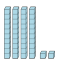

©Mobius Academy