Mobius Math Club Name:_____

Math worksheet on *'Base 10 Blocks - Counting - Picture to Number - Hundreds, Tens, and Ones (Level 2)'*. Part of a broader unit on *'Ten Groups - Counting'*

Learn online: app.mobius.academy/math/units/ten_groups_counting_intro/

1

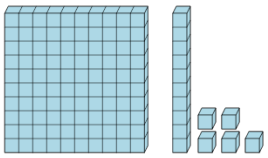

Find the total number of blocks

a	b	c
15	1545	248
d	**e**	**f**
115	412	441

2

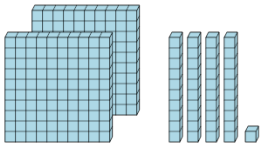

Find the total number of blocks

a	b	c
533	342	241
d	**e**	**f**
305	182	641

3

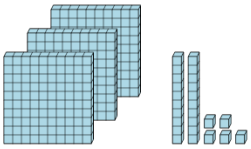

Find the total number of blocks

a	b	c
130	242	649
d	**e**	**f**
468	325	748

4

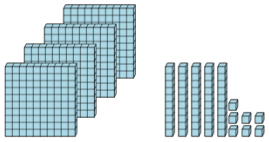

Find the total number of blocks

a	b	c
295	711	645
d	**e**	**f**
457	221	418

5

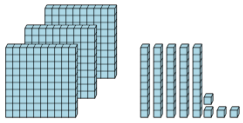

Find the total number of blocks

a	b	c
543	336	798
d	**e**	**f**
2226	547	354

6

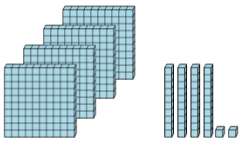

Find the total number of blocks

a	b	c
472	4835	116
d	**e**	**f**
2505	811	442

7

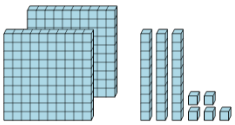

Find the total number of blocks

a	b	c
426	3554	3350
d	**e**	**f**
235	622	2109

©Mobius Math Club