Math worksheet on *'Base 10 Blocks - Counting - Picture to Places - Thousands, Hundreds and Tens (Level 1)'*. Part of a broader unit on *'Base Ten Blocks - Counting Practice'*

Learn online: app.mobius.academy/math/units/base_ten_blocks_counting_practice/

1

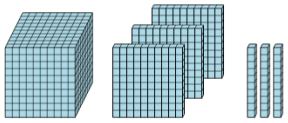

Count the different base ten blocks

- **a** 1 hundred, 5 tens, and 4 ones
- **b** 3 thousands, 4 hundreds, and 2 tens
- **c** 3 thousands, 2 hundreds, and 7 tens
- **d** 2 thousands, 3 hundreds, and 4 tens
- **e** 1 thousand, 3 hundreds, and 3 tens
- **f** 5 thousands, and 4 tens

2

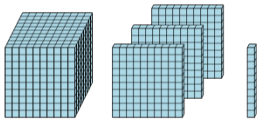

Count the different base ten blocks

- **a** 1 thousand, 3 hundreds, and 1 ten
- **b** 3 thousands, 3 hundreds, 1 ten, and 3 ones
- **c** 2 thousands, 2 hundreds, and 2 tens
- **d** 4 thousands, 7 hundreds, and 3 tens
- **e** 4 thousands, 3 hundreds, and 4 tens
- **f** 1 thousand, and 3 tens

3

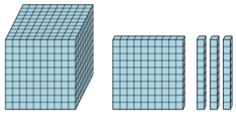

Count the different base ten blocks

- **a** 4 thousands, 2 hundreds, and 3 tens
- **b** 2 thousands, and 3 tens
- **c** 2 thousands
- **d** 1 thousand, and 3 hundreds
- **e** 1 thousand, 1 hundred, and 3 tens
- **f** 4 thousands, 2 hundreds, 2 tens, and 4 ones

4

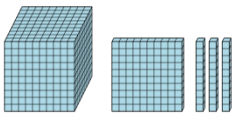

Count the different base ten blocks

- **a** 4 thousands, 3 hundreds, and 5 tens
- **b** 2 thousands, 4 hundreds, and 4 tens
- **c** 4 thousands, 1 hundred, 6 tens, and 3 ones
- **d** 1 thousand, 1 hundred, and 3 tens
- **e** 4 thousands, 4 hundreds, 7 tens, and 4 ones
- **f** 2 thousands, 1 hundred, 2 tens, and 4 ones

5

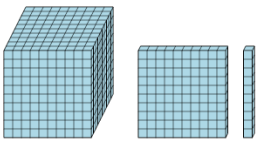

Count the different base ten blocks

- **a** 4 thousands, 3 hundreds, and 4 tens
- **b** 3 thousands, 1 hundred, and 3 tens
- **c** 3 thousands, 2 hundreds, and 4 tens
- **d** 1 thousand, 1 hundred, and 1 ten
- **e** 2 thousands, 4 hundreds, and 3 tens
- **f** 1 thousand, 4 hundreds, 1 ten, and 5 ones

6

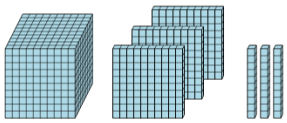

Count the different base ten blocks

- **a** 2 thousands, 7 hundreds, and 1 ten
- **b** 1 thousand, 3 hundreds, and 3 tens
- **c** 5 thousands, and 2 hundreds
- **d** 2 thousands, 3 hundreds, and 2 tens
- **e** 1 hundred, and 3 tens
- **f** 2 thousands, 2 hundreds, and 5 tens

7

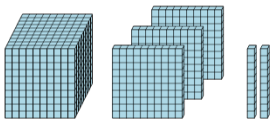

Count the different base ten blocks

- **a** 4 thousands, 5 hundreds, and 1 ten
- **b** 3 thousands, 2 hundreds, and 2 ones
- **c** 2 thousands, 6 hundreds, 1 ten, and 4 ones
- **d** 1 thousand, 3 hundreds, and 2 tens
- **e** 4 thousands, 2 hundreds, and 1 ten
- **f** 5 thousands, 1 hundred, and 3 tens