mobius

Math worksheet on *'Coin Math - Less or Greater to Alligator - Nickels, Dimes (Level 1)'*. Part of a broader unit on *'Coin Math Comparing - Intro'*

Learn online: app.mobius.academy/math/units/coin_math_compare_intro/

1

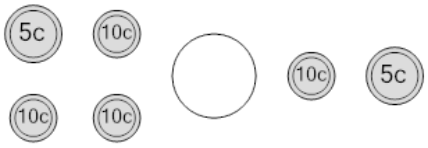

Which way would the alligator face to eat the coins with the largest value?

a 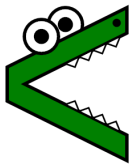 b 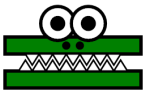 c 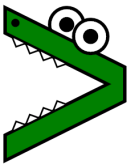

2

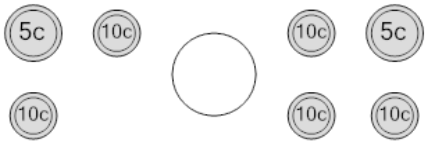

Which way would the alligator face to eat the coins with the largest value?

a 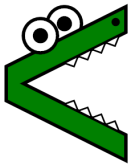 b 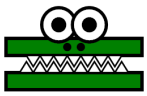 c 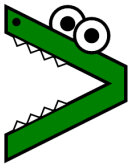

3

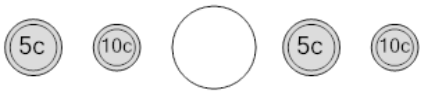

Which way would the alligator face to eat the coins with the largest value?

a 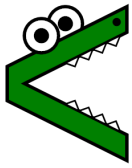 b 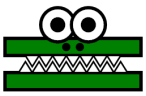 c 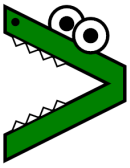

4

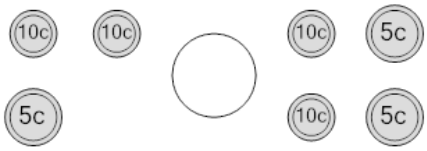

Which way would the alligator face to eat the coins with the largest value?

a 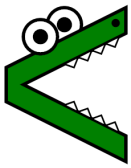 b 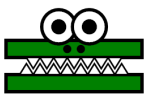 c 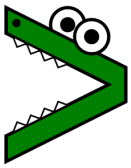

5

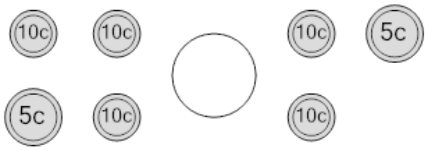

Which way would the alligator face to eat the coins with the largest value?

a 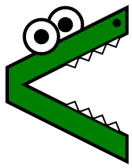 b 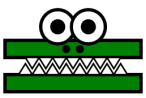 c 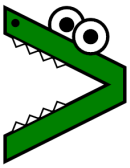

6

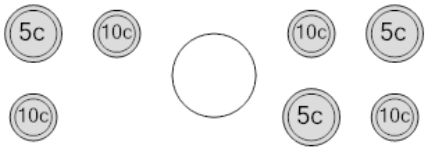

Which way would the alligator face to eat the coins with the largest value?

a 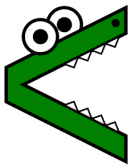 b 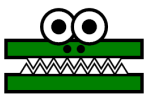 c 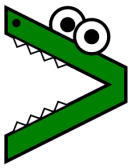

7

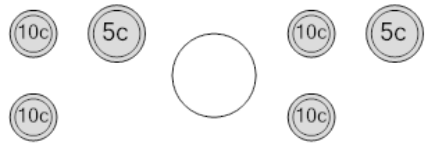

Which way would the alligator face to eat the coins with the largest value?

a 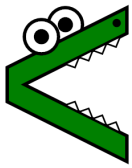 b 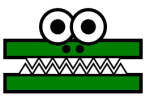 c 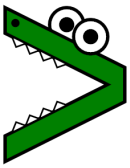