mobius

Math worksheet on *'Coin Math - Less or Greater to Symbol - Pennies (Level 1)'*. Part of a broader unit on *'Coin Math Comparing - Intro'*

Learn online: app.mobius.academy/math/units/coin_math_compare_intro/

1

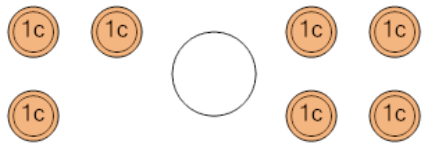

Is the value of the first group less than, greater than, or equal to the second group?

a	b	c
<	=	>

2

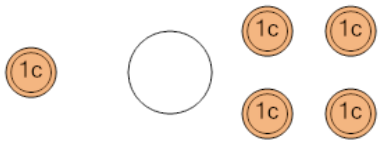

Is the value of the first group less than, greater than, or equal to the second group?

a	b	c
<	=	>

3

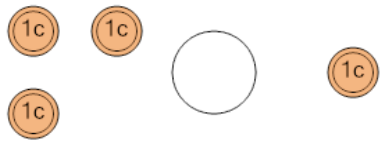

Is the value of the first group less than, greater than, or equal to the second group?

a	b	c
<	=	>

4

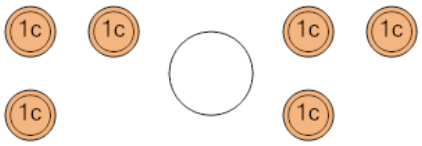

Is the value of the first group less than, greater than, or equal to the second group?

a	b	c
<	=	>

5

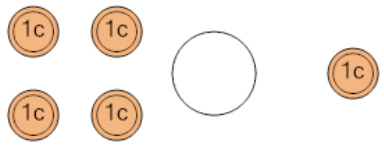

Is the value of the first group less than, greater than, or equal to the second group?

a	b	c
<	=	>

6

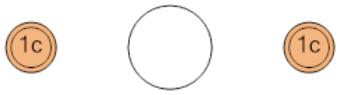

Is the value of the first group less than, greater than, or equal to the second group?

a	b	c
<	=	>

7

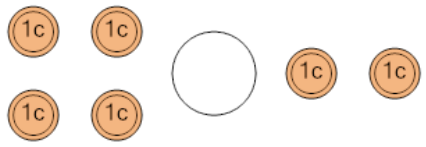

Is the value of the first group less than, greater than, or equal to the second group?

a	b	c
<	=	>

©Mobius Math Club