mobius

Math worksheet on *'Coin Math - Less or Greater to Words - Dimes (Level 1)'*. Part of a broader unit on *'Coin Math Comparing - Intro'*

Learn online: app.mobius.academy/math/units/coin_math_compare_intro/

1

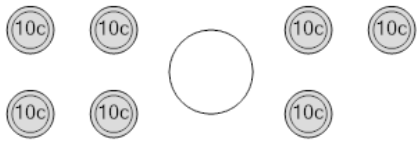

Is the value of the first group less than, greater than, or equal to the second group?

a	less	b	equals
c	greater		

2

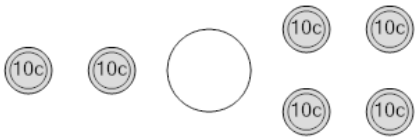

Is the value of the first group less than, greater than, or equal to the second group?

a	less	b	equals
c	greater		

3

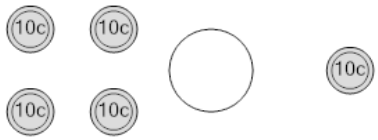

Is the value of the first group less than, greater than, or equal to the second group?

a	less	b	equals
c	greater		

4

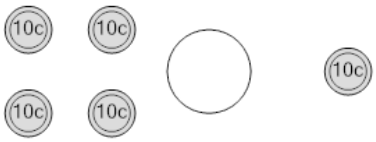

Is the value of the first group less than, greater than, or equal to the second group?

a	less	b	equals
c	greater		

5

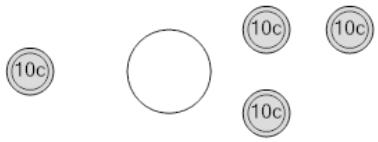

Is the value of the first group less than, greater than, or equal to the second group?

a	less	b	equals
c	greater		

6

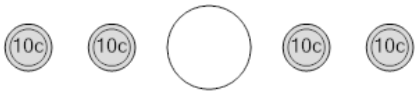

Is the value of the first group less than, greater than, or equal to the second group?

a	less	b	equals
c	greater		

7

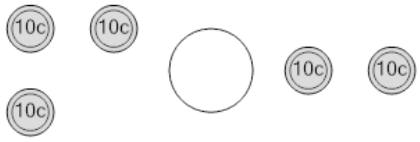

Is the value of the first group less than, greater than, or equal to the second group?

a	less	b	equals
c	greater		