Mobius Math Academy Name:_____

Math worksheet on *'Graphing - Bar Graph (Double) - Average at Point (Level 2)'*. Part of a broader unit on *'Data and Graphs (Mins, Max, Averages) - Practice'*

Learn online:

app.mobius.academy/math/units/data_graphing_sums_and_averages_practice/

1

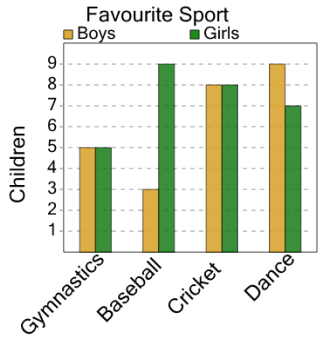

How many boys or girls on average like gymnastics?

a 8	b 0	c 3
d 5	e 12	f 2

2

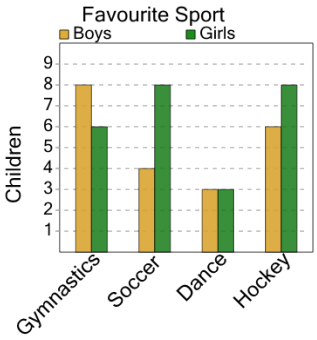

How many boys or girls on average like hockey?

a 1	b 14	c 3
d 9	e 7	f 6

3

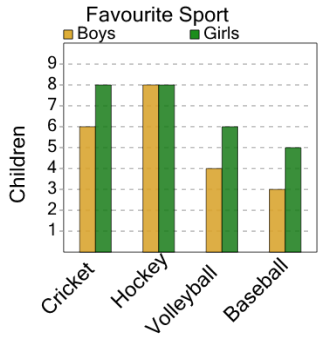

How many boys or girls on average like volleyball?

a 3	b 12	c 1
d 6	e 5	f 8

4

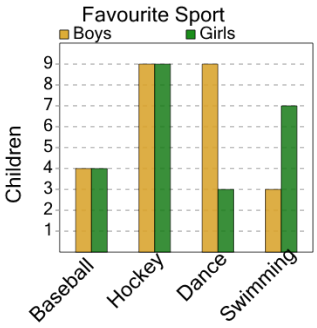

How many boys or girls on average like swimming?

a 2	b 4	c 11
d 5	e 10	f 0

5

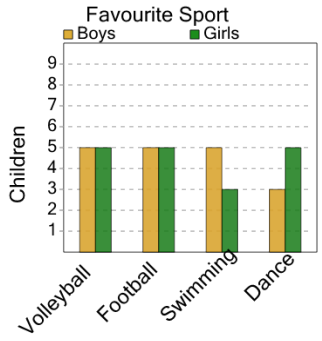

How many boys or girls on average like swimming?

a 4	b 10	c 1
d 11	e 2	

6

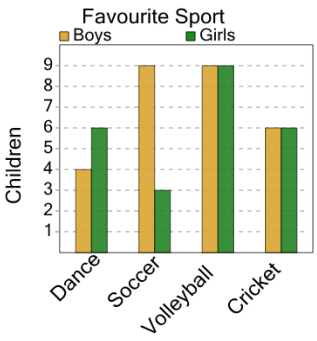

How many boys or girls on average like soccer?

a 9	b 6	c 12
d 1	e 2	f 8

7

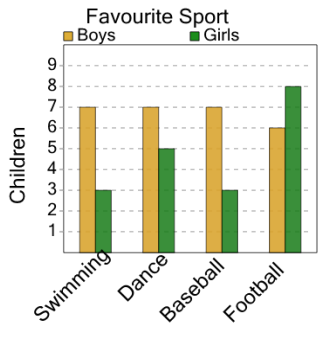

How many boys or girls on average like football?

a 7	b 1	c 10
d 6	e 5	f 0

©Mobius Academy