Mobius Math Academy Name:_____

Math worksheet on *'Graphing - Bar Graph (Double) - Average of Series (Level 2)'*. Part of a broader unit on *'Data and Graphs (Mins, Max, Averages) - Practice'*

Learn online:

app.mobius.academy/math/units/data_graphing_sums_and_averages_practice/

1

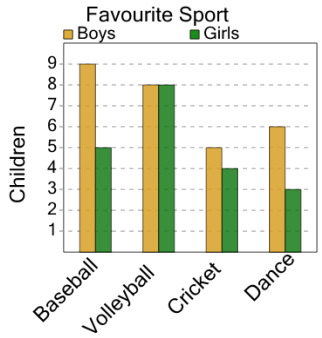

What is the average number of girls who like each sport?

a 12	**b** 3	**c** 10
d 0	**e** 5	**f** 2

2

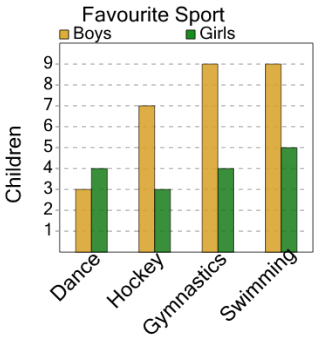

What is the average number of boys who like each sport?

a 7	**b** 5	**c** 14
d 9	**e** 13	**f** 4

3

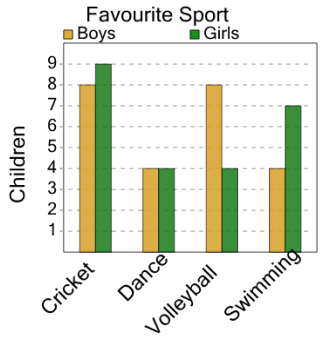

What is the average number of boys who like each sport?

a 0	**b** 8	**c** 5
d 10	**e** 6	**f** 3

4

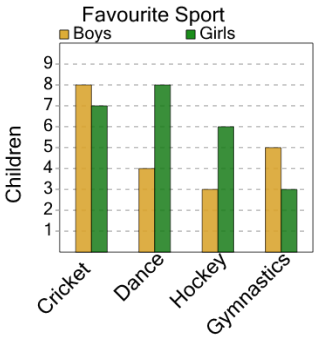

What is the average number of boys who like each sport?

a 6	**b** 4	**c** 2
d 1	**e** 3	**f** 5

5

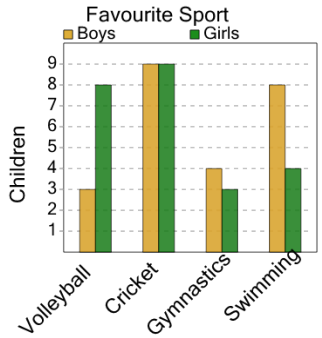

What is the average number of girls who like each sport?

a 1	**b** 0	**c** 12
d 3	**e** 6	**f** 13

6

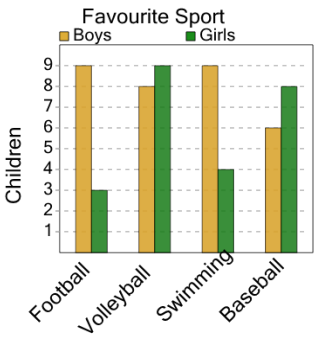

What is the average number of boys who like each sport?

a 13	**b** 6	**c** 2
d 8	**e** 14	**f** 3

7

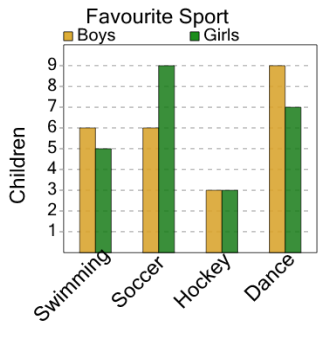

What is the average number of girls who like each sport?

a 9	**b** 3	**c** 6
d 2	**e** 4	**f** 11