Mobius Math Academy Name:_____

Math worksheet on *'Graphing - Bar Graph (Double) - Average Overall (Level 2)'*. Part of a broader unit on *'Data and Graphs (Mins, Max, Averages) - Practice'*

Learn online:

app.mobius.academy/math/units/data_graphing_sums_and_averages_practice/

1

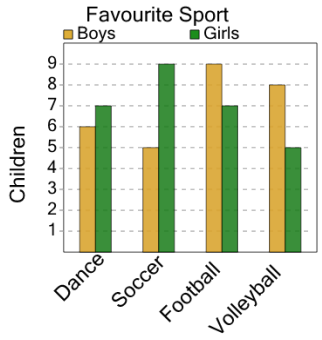

What is the average number of children who like each sport?

a 16	**b** 18	**c** 12
d 19	**e** 14	**f** 8

2

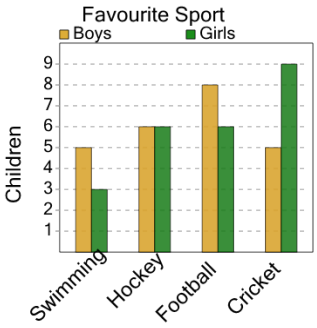

What is the average number of children who like each sport?

a 14	**b** 12	**c** 17
d 15	**e** 7	**f** 9

3

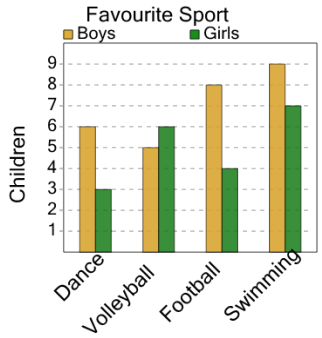

What is the average number of children who like each sport?

a 15	**b** 6	**c** 18
d 5	**e** 12	

4

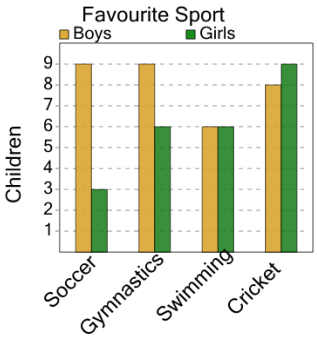

What is the average number of children who like each sport?

a 14	**b** 21	**c** 10
d 18	**e** 6	**f** 17

5

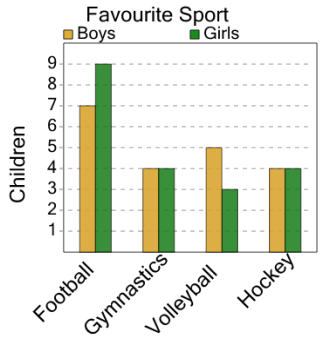

What is the average number of children who like each sport?

a 17	**b** 5	**c** 14
d 15	**e** 6	**f** 10

6

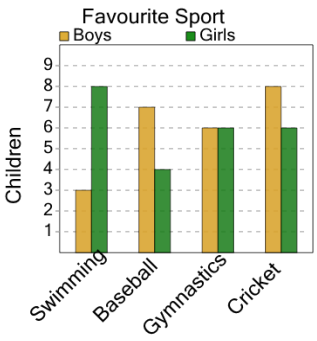

What is the average number of children who like each sport?

a 6	**b** 18	**c** 12
d 17	**e** 19	**f** 9

7

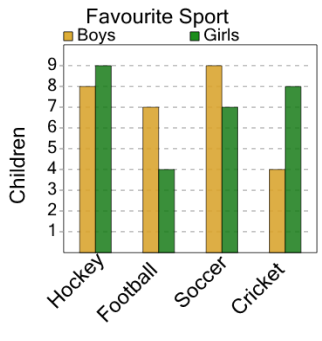

What is the average number of children who like each sport?

a 17	**b** 8	**c** 18
d 14	**e** 12	**f** 10