Math worksheet on *'Graphing - Bar Graph (Double) - Difference of Two (Level 3)'*. Part of a broader unit on *'Data and Graphs - Advanced'*

Learn online: app.mobius.academy/math/units/data_graphing_advanced/

1

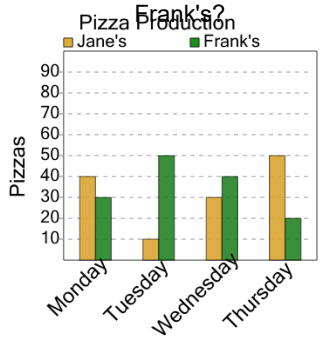

How many more pizzas were made on Thursday at Jane's than on Wednesday at Frank's?

a	b	c
50	20	30
d	**e**	**f**
60	10	70

2

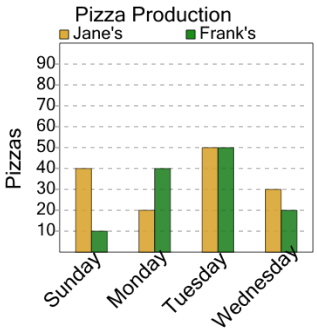

How many more pizzas were made on Tuesday at Frank's than on Wednesday at Jane's?

a	b	c
50	60	80
d	**e**	**f**
70	90	20

3

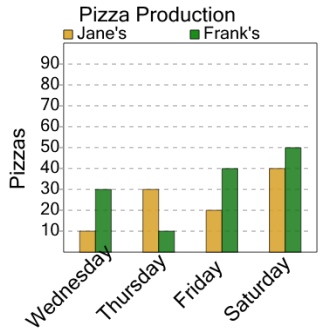

How many more pizzas were made on Thursday at Frank's than on Wednesday at Jane's?

a	b	c
10	0	50
d	**e**	**f**
70	30	60

4

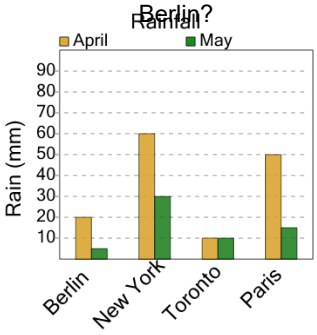

How many more millimeters of rain were there during April in New York than during May in Berlin?

a	b	c
65	55	25
d	**e**	**f**
75	50	20

5

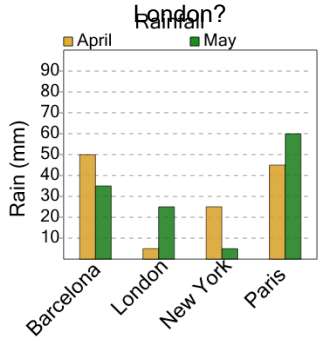

How many more millimeters of rain were there during April in Barcelona than during May in London?

a	b	c
15	10	5
d	**e**	**f**
35	25	0

6

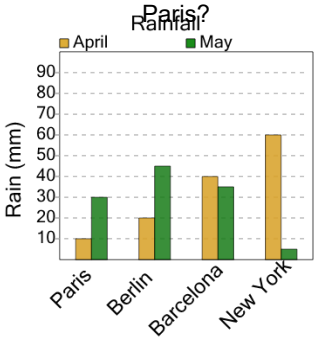

How many more millimeters of rain were there during April in New York than during May in Paris?

a	b	c
0	30	15
d	**e**	**f**
35	20	65

7

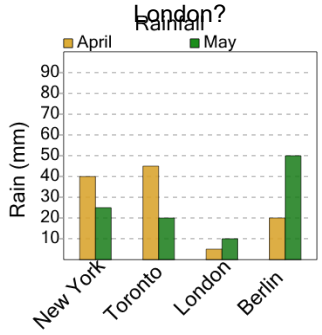

How many more millimeters of rain were there during May in Toronto than during April in London?

a	b	c
5	0	15
d	**e**	**f**
30	20	50

©Mobius Math Club