Mobius Math Club Name:_____

Math worksheet on *'Graphing - Bar Graph (Double) - Maximum of Series (Level 2)'*. Part of a broader unit on *'Data and Graphs - Practice'*

Learn online: app.mobius.academy/math/units/data_graphing_practice/

1

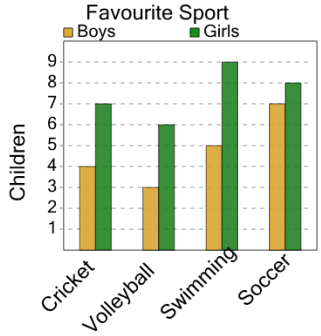

What sport do the largest number of girls like?

a Volleyball	**b** Swimming
c Soccer	**d** Cricket

2

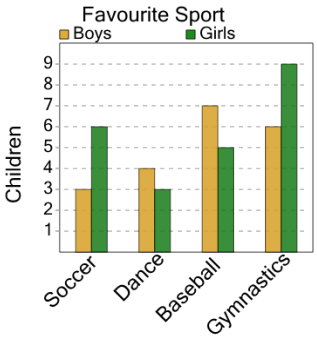

What sport do the largest number of girls like?

a Baseball	**b** Soccer
c Gymnastics	

3

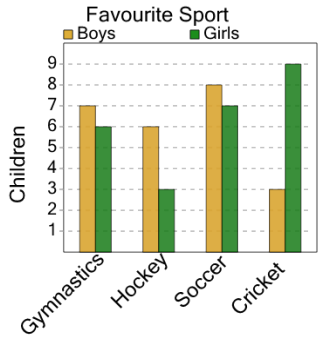

What sport do the largest number of girls like?

a Cricket	**b** Hockey
c Gymnastics	

4

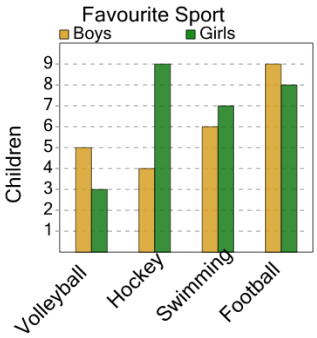

What sport do the largest number of boys like?

a Swimming	**b** Volleyball
c Hockey	**d** Football

5

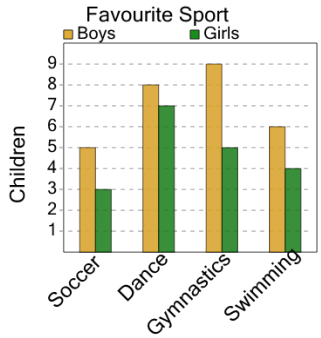

What sport do the largest number of boys like?

a Swimming	**b** Gymnastics
c Soccer	**d** Dance

6

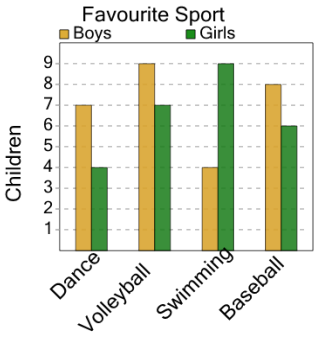

What sport do the largest number of boys like?

a Dance	**b** Swimming
c Volleyball	**d** Baseball

7

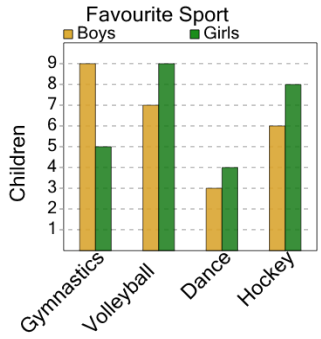

What sport do the largest number of girls like?

a Hockey	**b** Gymnastics
c Dance	**d** Volleyball

©Mobius Math Club