Mobius Math Club Name:_____

Math worksheet on *'Graphing - Bar Graph (Double) - Minimum of Series (Level 3)'*. Part of a broader unit on *'Data and Graphs - Practice'*

Learn online: app.mobius.academy/math/units/data_graphing_practice/

1

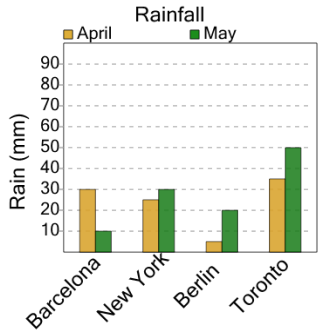

What city had the least amount of rain in May?

a Barcelona
b New York
c Toronto
d Berlin

2

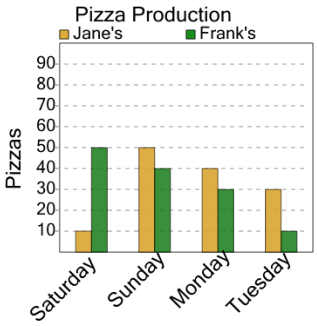

On what day were the fewest pizzas made at Jane's?

a Monday
b Sunday
c Saturday
d Tuesday

3

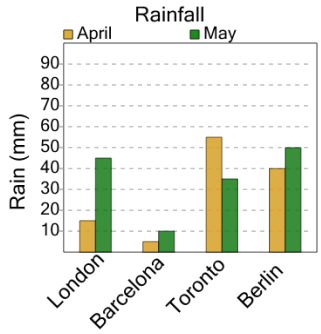

What city had the least amount of rain in April?

a Berlin
b Barcelona
c London
d Toronto

4

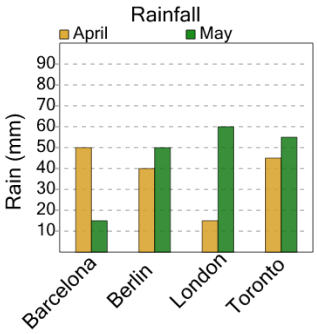

What city had the least amount of rain in May?

a Barcelona
b Berlin
c London

5

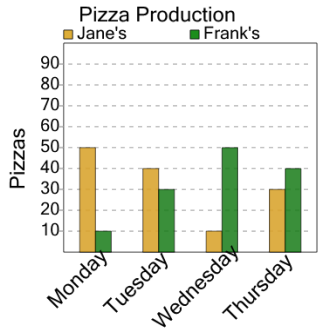

On what day were the fewest pizzas made at Frank's?

a Tuesday
b Monday
c Thursday

6

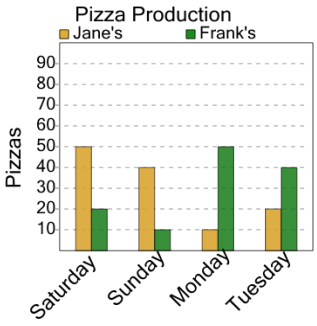

On what day were the fewest pizzas made at Jane's?

a Saturday
b Monday
c Sunday
d Tuesday

7

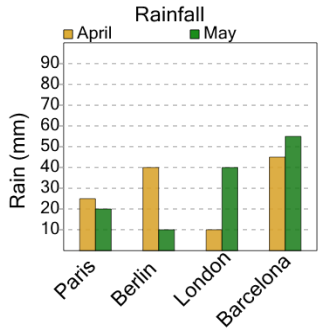

What city had the least amount of rain in May?

a Barcelona
b London
c Berlin

©Mobius Math Club