Mobius Math Academy Name:_____

Math worksheet on *'Graphing - Bar Graph (Double) - Total at Point (Level 1)'*. Part of a broader unit on *'Data and Graphs (Mins, Max, Averages) - Practice'*

Learn online:

app.mobius.academy/math/units/data_graphing_sums_and_averages_practice/

1

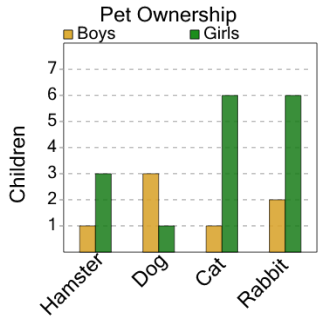

How many total boys and girls have cats?

a	b	c
7	3	9
d	**e**	**f**
10	2	0

2

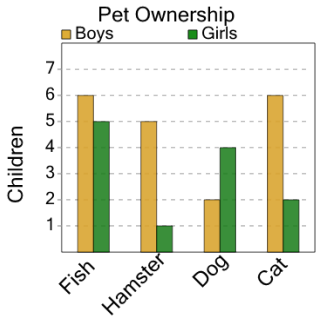

How many total boys and girls have hamsters?

a	b	c
3	6	9
d	**e**	
11	2	

3

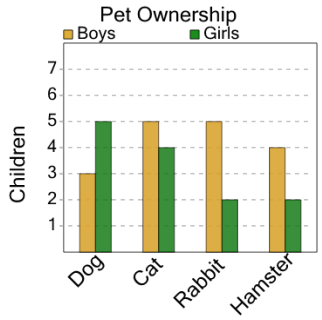

How many total boys and girls have hamsters?

a	b	c
1	6	11
d	**e**	
3	2	

4

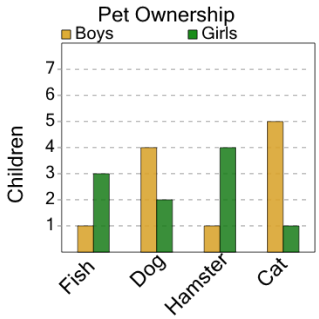

How many total boys and girls have fishs?

a	b	c
1	4	2
d	**e**	
10	0	

5

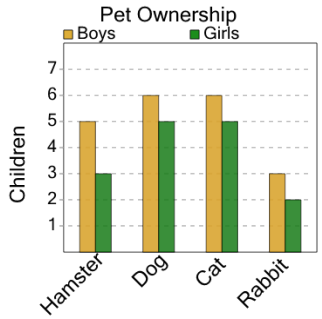

How many total boys and girls have cats?

a	b	c
7	4	11
d	**e**	**f**
13	17	9

6

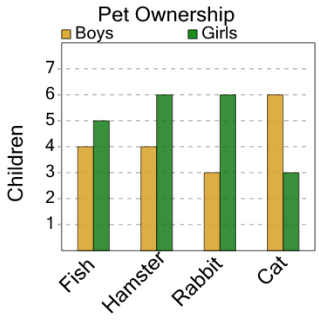

How many total boys and girls have fishs?

a	b	c
6	3	9
d	**e**	**f**
11	7	14

7

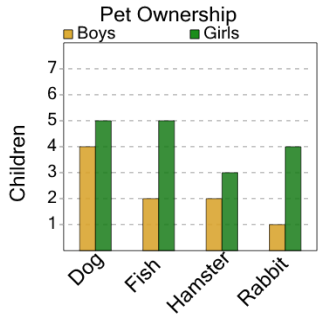

How many total boys and girls have rabbits?

a	b	c
1	5	7
d	**e**	**f**
9	2	3

©Mobius Academy