Math worksheet on *'Graphing - Bar Graph (Double) - Total at Point (Level 2)'*. Part of a broader unit on *'Data and Graphs - Advanced'*

Learn online: app.mobius.academy/math/units/data_graphing_advanced/

1

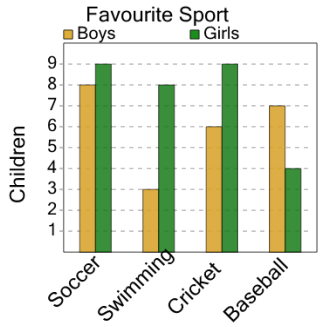

How many total boys and girls like baseball?

a 18	**b** 9	**c** 11
d 5	**e** 13	**f** 4

2

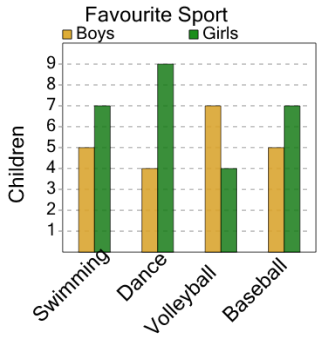

How many total boys and girls like baseball?

a 14	**b** 17	**c** 16
d 4	**e** 5	**f** 12

3

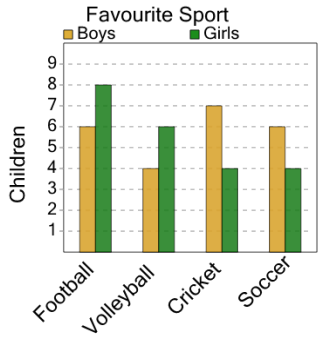

How many total boys and girls like soccer?

a 10	**b** 7	**c** 6
d 15	**e** 14	**f** 5

4

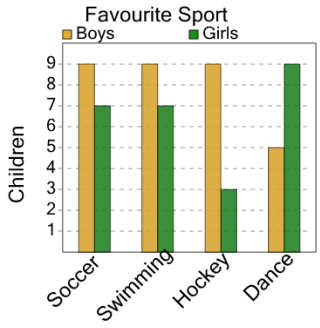

How many total boys and girls like hockey?

a 12	**b** 9	**c** 19
d 8	**e** 18	**f** 6

5

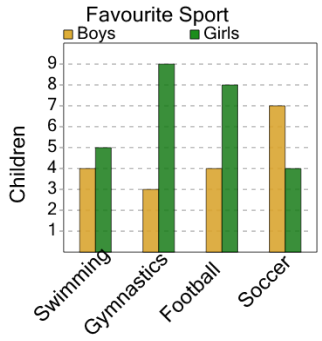

How many total boys and girls like soccer?

a 9	**b** 7	**c** 17
d 11	**e** 16	**f** 5

6

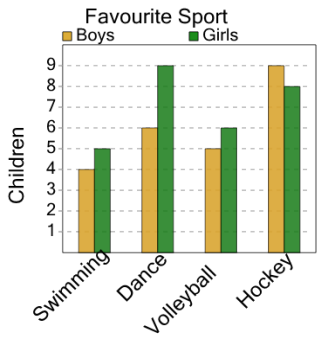

How many total boys and girls like hockey?

a 22	**b** 9	**c** 15
d 21	**e** 23	**f** 17

7

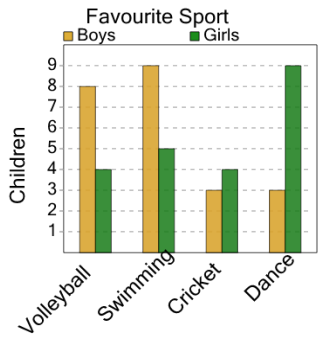

How many total boys and girls like swimming?

a 11	**b** 14	**c** 6
d 9	**e** 21	**f** 8

©Mobius Math Club