Mobius Math Academy Name:_____

Math worksheet on *'Graphing - Bar Graph (Double) - Total of Series (Level 1)'*. Part of a broader unit on *'Data and Graphs - Advanced'*

Learn online: app.mobius.academy/math/units/data_graphing_advanced/

1

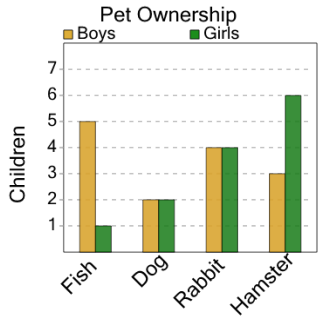

How many total girls were surveyed?

a 18	b 7	c 9
d 19	e 17	f 13

2

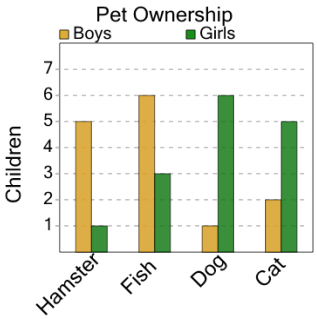

How many total boys were surveyed?

a 6	b 14	c 12
d 17	e 11	f 7

3

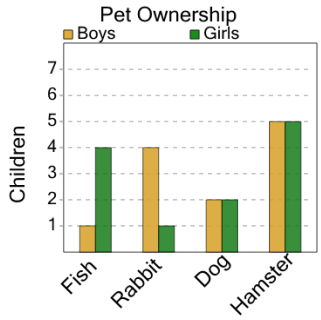

How many total boys were surveyed?

a 18	b 12	c 16
d 14	e 7	

4

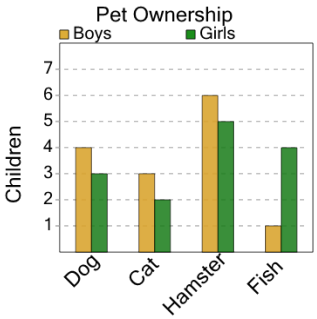

How many total boys were surveyed?

a 7	b 6	c 9
d 21	e 12	f 14

5

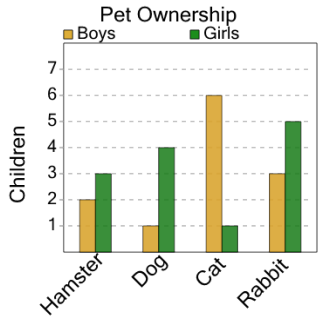

How many total girls were surveyed?

a 8	b 19	c 13
d 16	e 5	f 11

6

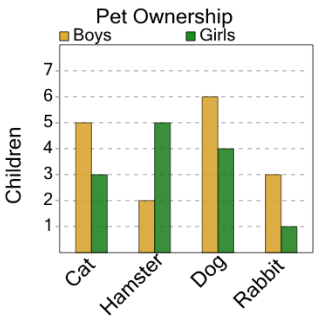

How many total girls were surveyed?

a 11	b 18	c 7
d 10	e 13	

7

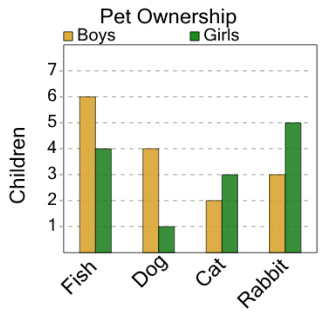

How many total boys were surveyed?

a 10	b 20	c 11
d 15	e 8	f 22