Mobius Math Club Name:_____

Math worksheet on *'Graphing - Bar Graph (Single) - Average of Series (Level 2)'*. Part of a broader unit on *'Data and Graphs - Practice'*

Learn online: app.mobius.academy/math/units/data_graphing_practice/

1

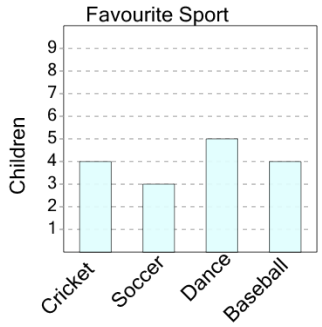

What is the average number of kids who like each sport?

a 4	**b** 2	**c** 7
d 1	**e** 0	**f** 5

2

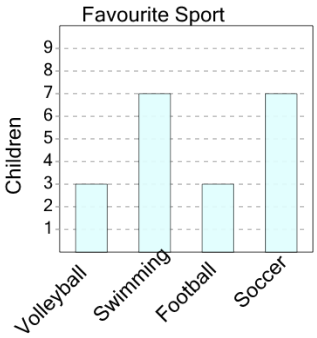

What is the average number of kids who like each sport?

a 12	**b** 8	**c** 11
d 2	**e** 7	**f** 5

3

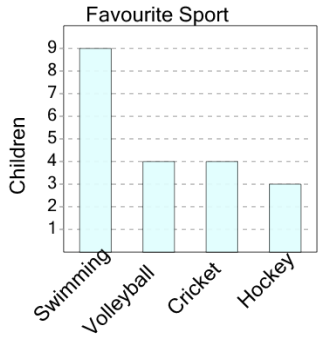

What is the average number of kids who like each sport?

a 1	**b** 5	**c** 12
d 6	**e** 0	**f** 8

4

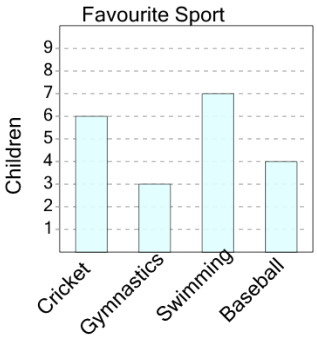

What is the average number of kids who like each sport?

a 5	**b** 1	**c** 10
d 0	**e** 7	**f** 3

5

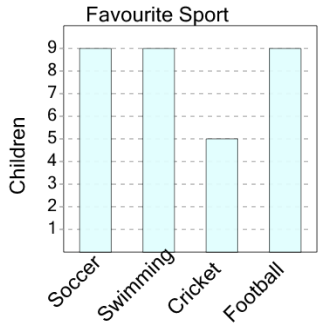

What is the average number of kids who like each sport?

a 7	**b** 14	**c** 4
d 15	**e** 13	**f** 8

6

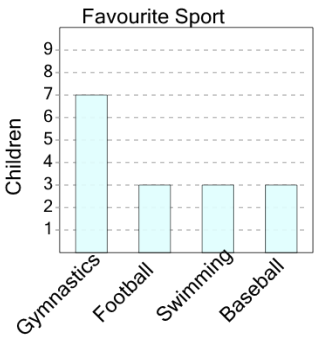

What is the average number of kids who like each sport?

a 1	**b** 8	**c** 7
d 9	**e** 6	**f** 4

7

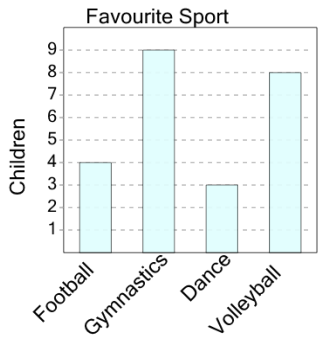

What is the average number of kids who like each sport?

a 6	**b** 12	**c** 5
d 2	**e** 4	**f** 11

©Mobius Math Club