Mobius Math Academy Name:_____

Math worksheet on *'Graphing - Bar Graph (Single) - Difference of Two (Level 1)'*. Part of a broader unit on *'Data and Graphs - Intro'*

Learn online: app.mobius.academy/math/units/data_graphing_intro/

1

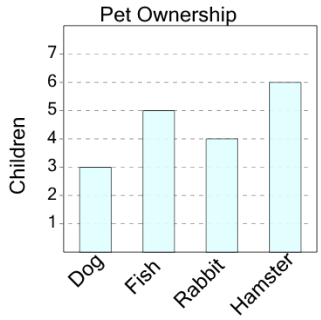

How many more kids have a fish than a dog as a pet?

a 6	**b** 2	**c** 4
d 0	**e** 3	**f** 7

2

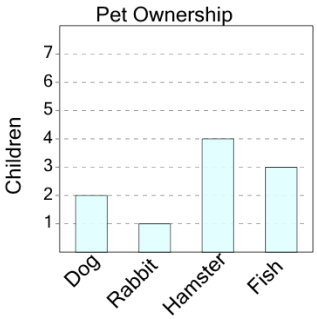

How many more kids have a hamster than a rabbit as a pet?

a 6	**b** 3	**c** 5
d 1	**e** 8	**f** 9

3

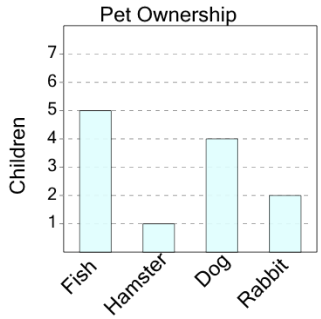

How many more kids have a fish than a rabbit as a pet?

a 3	**b** 4	**c** 9
d 8	**e** 5	**f** 1

4

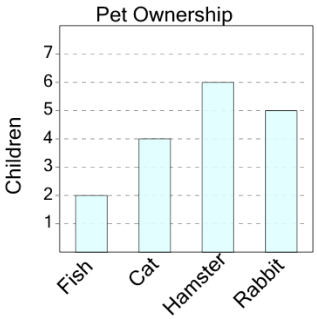

How many more kids have a rabbit than a fish as a pet?

a 3	**b** 9	**c** 4
d 10	**e** 1	**f** 2

5

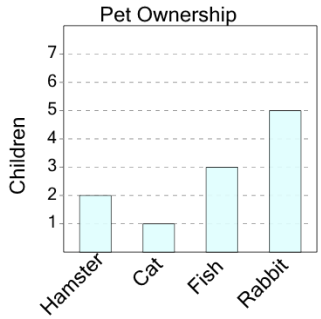

How many more kids have a fish than a cat as a pet?

a 4	**b** 2	**c** 0
d 5	**e** 3	**f** 6

6

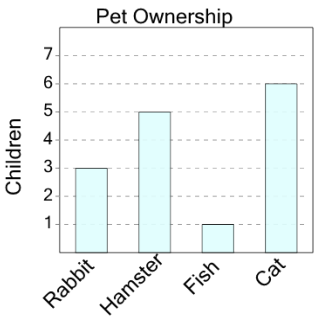

How many more kids have a cat than a fish as a pet?

a 6	**b** 3	**c** 1
d 10	**e** 0	**f** 5

7

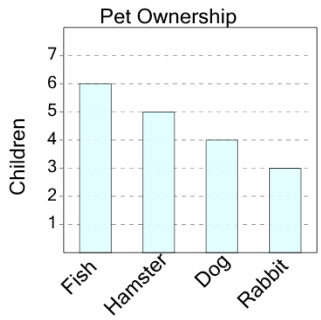

How many more kids have a fish than a dog as a pet?

a 2	**b** 3	**c** 6
d 1		

©Mobius Academy