Mobius Math Club Name:_____

Math worksheet on *'Graphing - Bar Graph (Single) - Minimum (Level 3)'*. Part of a broader unit on *'Data and Graphs - Intro'*

Learn online: app.mobius.academy/math/units/data_graphing_intro/

1

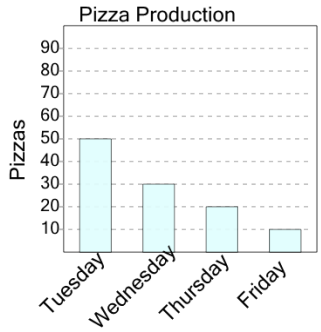

On what day were the fewest pizzas made?

a Wednesday
b Thursday
c Tuesday
d Friday

2

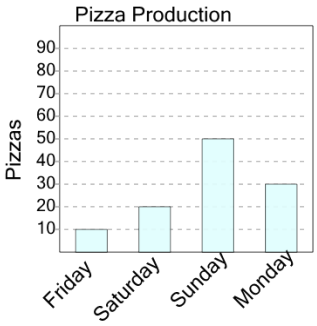

On what day were the fewest pizzas made?

a Sunday
b Saturday
c Monday
d Friday

3

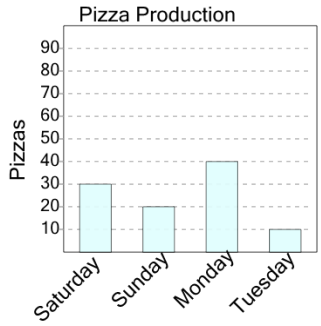

On what day were the fewest pizzas made?

a Saturday
b Tuesday
c Monday
d Sunday

4

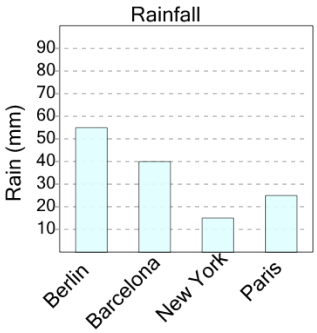

What city had the least amount of rain?

a Barcelona
b Paris
c New York
d Berlin

5

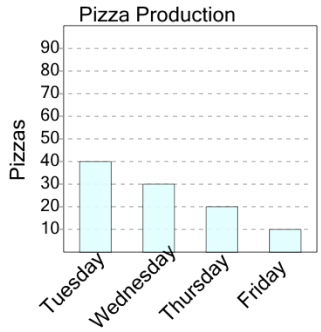

On what day were the fewest pizzas made?

a Tuesday
b Thursday
c Friday

6

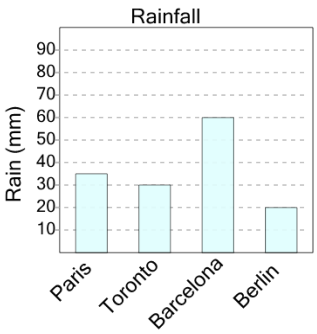

What city had the least amount of rain?

a Berlin
b Barcelona
c Paris

7

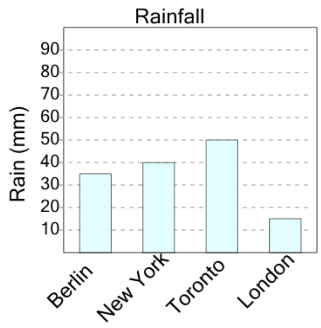

What city had the least amount of rain?

a London
b Toronto
c Berlin
d New York

©Mobius Math Club