Mobius Math Club Name:_____

Math worksheet on *'Graphing - Bar Graph (Single) - Read Category (Level 2)'*. Part of a broader unit on *'Data and Graphs - Intro'*

Learn online: app.mobius.academy/math/units/data_graphing_intro/

1

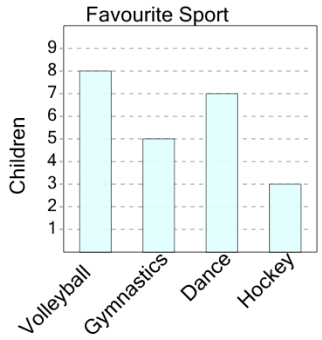

What sport do 7 children like most?

a Volleyball
b Dance
c Hockey
d Gymnastics

2

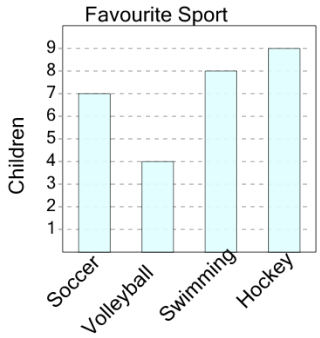

What sport do 9 children like most?

a Swimming
b Volleyball
c Soccer
d Hockey

3

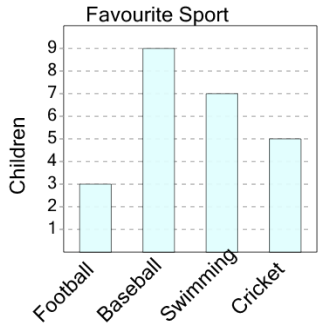

What sport do 3 children like most?

a Swimming
b Football
c Baseball
d Cricket

4

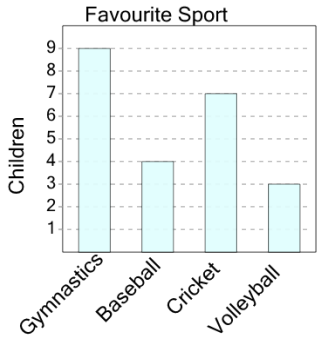

What sport do 4 children like most?

a Cricket
b Baseball
c Gymnastics
d Volleyball

5

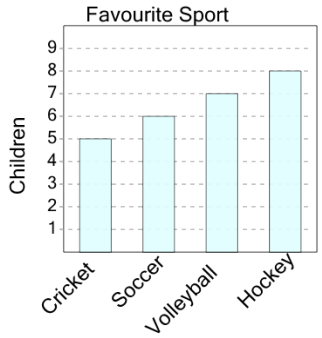

What sport do 7 children like most?

a Volleyball
b Cricket
c Soccer
d Hockey

6

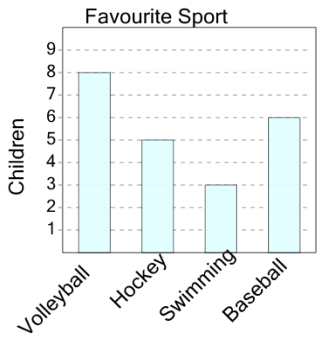

What sport do 6 children like most?

a Hockey
b Swimming
c Baseball
d Volleyball

7

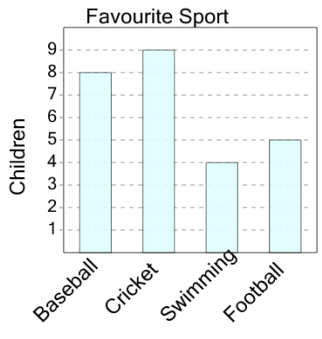

What sport do 4 children like most?

a Cricket
b Baseball
c Swimming
d Football

©Mobius Math Club