Mobius Math Club Name:_____

Math worksheet on *'Graphing - Bar Graph (Single) - Read Value (Level 1)'*. Part of a broader unit on *'Data and Graphs - Intro'*

Learn online: app.mobius.academy/math/units/data_graphing_intro/

1

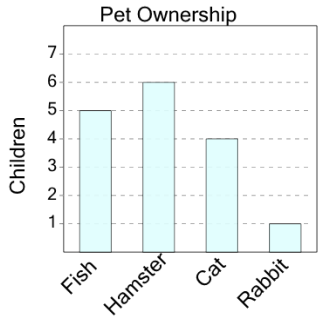

How many kids have a rabbit as a pet?

a 2	**b** 4	**c** 6
d 1	**e** 3	

2

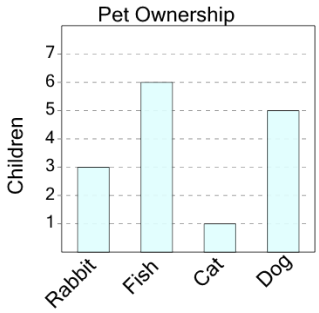

How many kids have a cat as a pet?

a 6	**b** 1	**c** 5
d 2	**e** 7	**f** 3

3

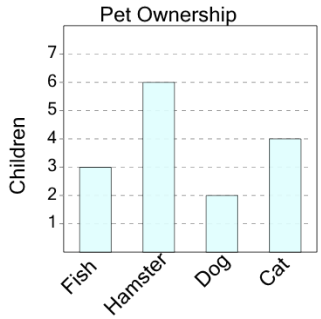

How many kids have a hamster as a pet?

a 6	**b** 3	**c** 10
d 1	**e** 4	**f** 2

4

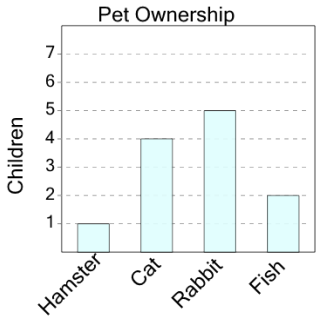

How many kids have a cat as a pet?

a 3	**b** 1	**c** 10
d 4	**e** 7	**f** 6

5

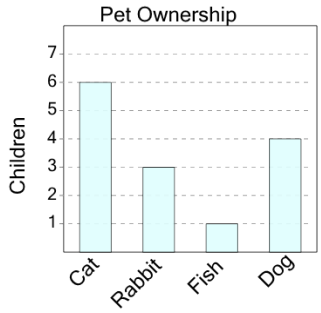

How many kids have a cat as a pet?

a 5	**b** 7	**c** 11
d 6	**e** 1	**f** 13

6

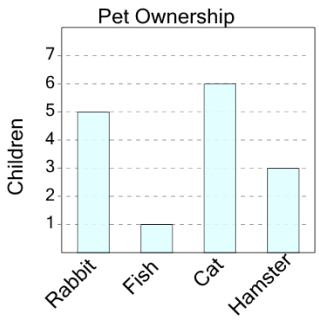

How many kids have a cat as a pet?

a 7	**b** 2	**c** 1
d 13	**e** 11	**f** 6

7

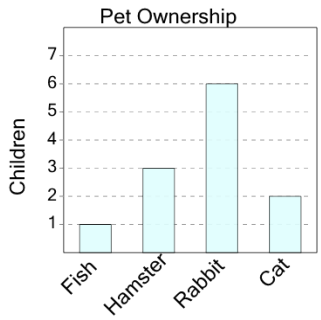

How many kids have a cat as a pet?

a 5	**b** 4	**c** 9
d 1	**e** 3	**f** 2

©Mobius Math Club