Math worksheet on *'Graphing - Bar Graph (Single) - Read Value (Level 2)'*. Part of a broader unit on *'Data and Graphs - Intro'*

Learn online: app.mobius.academy/math/units/data_graphing_intro/

1

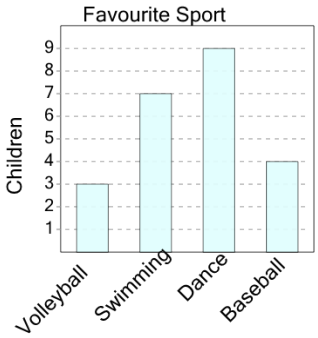

How many kids like dance as a sport?

a 4	**b** 5	**c** 9
d 13	**e** 3	**f** 10

2

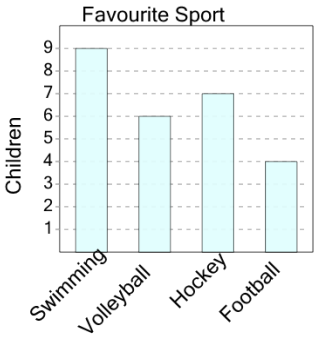

How many kids like swimming as a sport?

a 3	**b** 8	**c** 13
d 2	**e** 7	**f** 9

3

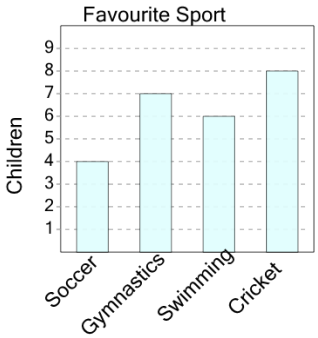

How many kids like soccer as a sport?

a 8	**b** 10	**c** 7
d 0	**e** 2	**f** 4

4

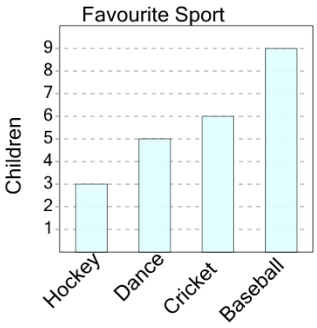

How many kids like baseball as a sport?

a 16	**b** 9	**c** 14
d 3	**e** 10	

5

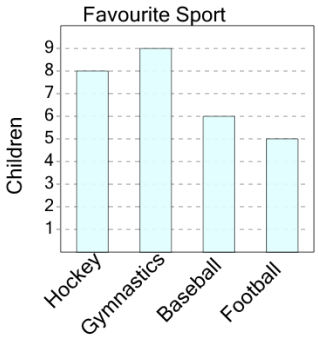

How many kids like baseball as a sport?

a 6	**b** 12	**c** 13
d 5	**e** 11	**f** 4

6

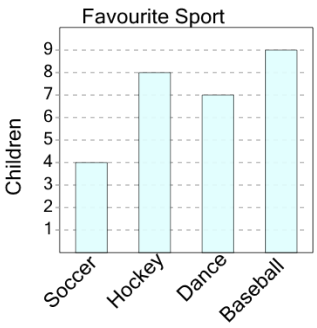

How many kids like soccer as a sport?

a 6	**b** 8	**c** 3
d 0	**e** 7	**f** 4

7

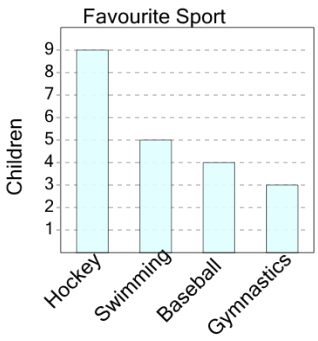

How many kids like swimming as a sport?

a 10	**b** 4	**c** 12
d 6	**e** 5	**f** 3

©Mobius Math Club