Mobius Math Academy Name:_____

mobius

Math worksheet on *'Graphing - Tally Chart - Minimum (Level 1)'*. Part of a broader unit on *'Data and Graphs - Intro'*

Learn online: app.mobius.academy/math/units/data_graphing_intro/

1

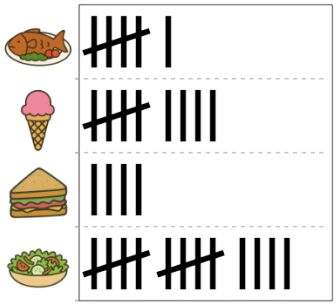

What food do the SMALLEST number of children like?

a Sandwich	**b** Ice Cream
c Salad	

2

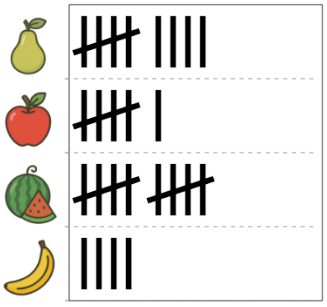

What fruit do the SMALLEST number of children like?

a Watermelon	**b** Banana
c Apple	**d** Pear

3

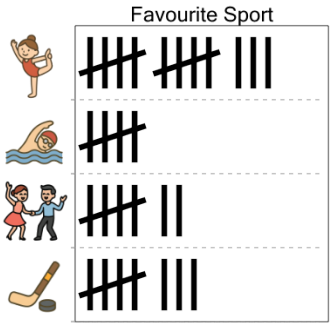

What sport do the SMALLEST number of children like?

a Hockey	**b** Dance
c Swimming	**d** Gymnastics

4

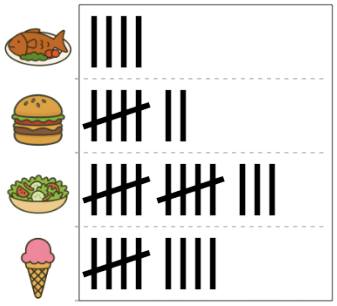

What food do the SMALLEST number of children like?

a Fish	**b** Hamburger
c Ice Cream	**d** Salad

5

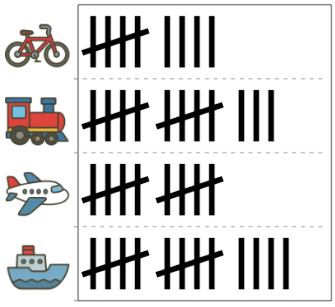

What transportation type do the SMALLEST number of children like?

a Plane	**b** Bike	**c** Ship

6

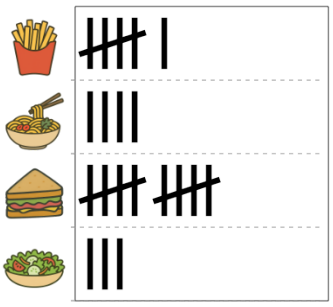

What food do the SMALLEST number of children like?

a Sandwich	**b** Salad
c Noodles	**d** Fries

7

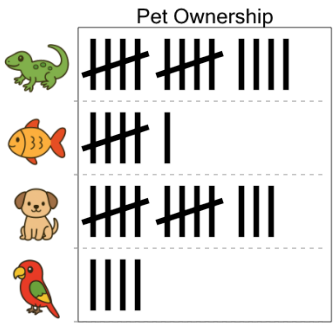

What pet do the SMALLEST number of children have?

a Bird	**b** Lizard
c Fish	