mobius

Math worksheet on *'Decimal Concept Comparison - Decimal Number Hundredths vs Decimal Number Hundredths (Level 1)'*. Part of a broader unit on *'Decimal Foundations - Advanced'*

Learn online: app.mobius.academy/math/units/decimals_foundations_advanced/

1 Choose the correct equality operator

0.41 ◯ 0.34

a	b	c
<	=	>

2 Choose the correct equality operator

0.21 ◯ 0.21

a	b	c
<	=	>

3 Choose the correct equality operator

0.62 ◯ 0.6

a	b	c
<	=	>

4 Choose the correct equality operator

0.48 ◯ 0.55

a	b	c
<	=	>

5 Choose the correct equality operator

0.74 ◯ 0.67

a	b	c
<	=	>

6 Choose the correct equality operator

0.43 ◯ 0.49

a	b	c
<	=	>

7 Choose the correct equality operator

0.94 ◯ 0.94

a	b	c
<	=	>

©Mobius Math Club