mobius

Math worksheet on *'Decimal Concept Comparison - Picture Hundredths vs Decimal Number Tenths (Level 1)'*. Part of a broader unit on *'Decimal Foundations - Advanced'*

Learn online: app.mobius.academy/math/units/decimals_foundations_advanced/

1

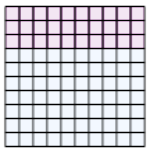

Choose the correct equality operator

○ 0.8

a	b	c
<	=	>

2

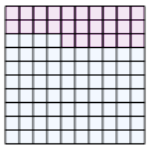

Choose the correct equality operator

○ 0.6

a	b	c
<	=	>

3

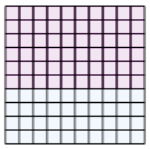

Choose the correct equality operator

○ 0.4

a	b	c
<	=	>

4

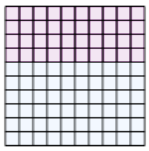

Choose the correct equality operator

○ 0.7

a	b	c
<	=	>

5 Choose the correct equality operator

0.4 ○

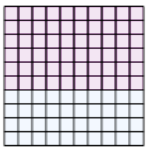

a	b	c
<	=	>

6 Choose the correct equality operator

0.7 ○

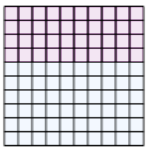

a	b	c
<	=	>

7 Choose the correct equality operator

0.8 ○

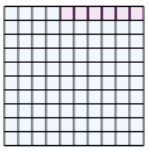

a	b	c
<	=	>

©Mobius Math Club