Math worksheet on *'Decimal Concept Comparison - Picture Tenths vs Decimal Number Tenths (Level 1)'*. Part of a broader unit on *'Decimal Foundations - Practice'*

Learn online: app.mobius.academy/math/units/decimals_foundations_practice/

1 Choose the correct equality operator

0.8 ○ 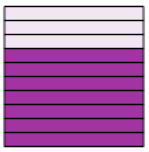

a	b	c
<	=	>

2 Choose the correct equality operator

0.3 ○ 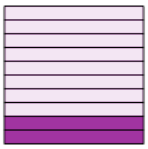

a	b	c
<	=	>

3 Choose the correct equality operator

0.5 ○ 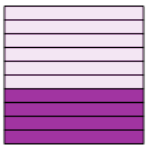

a	b	c
<	=	>

4 Choose the correct equality operator

0.6 ○ 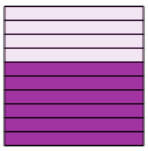

a	b	c
<	=	>

5 Choose the correct equality operator

0.9 ○ 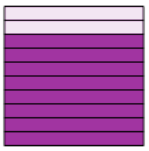

a	b	c
<	=	>

6 Choose the correct equality operator

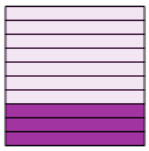 ○ 0.2

a	b	c
<	=	>

7 Choose the correct equality operator

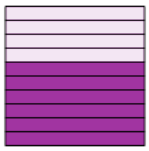 ○ 0.5

a	b	c
<	=	>