Mobius Math Academy Name:_____

Math worksheet on *'Decimal Concept Image - Fraction (10s) to Picture - Tenths (Level 1)'*. Part of a broader unit on *'Decimal Foundations - Intro'*

Learn online: app.mobius.academy/math/units/decimals_foundations_intro/

1

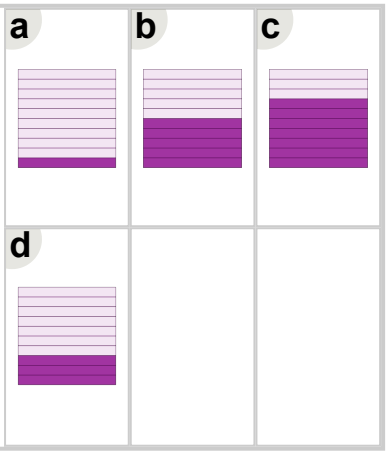

Which picture shows this fraction?

$$\frac{3}{10}$$

2

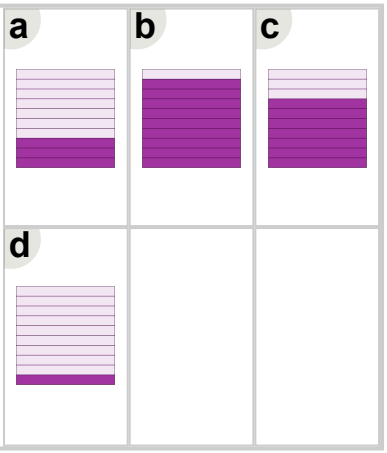

Which picture shows this fraction?

$$\frac{9}{10}$$

3

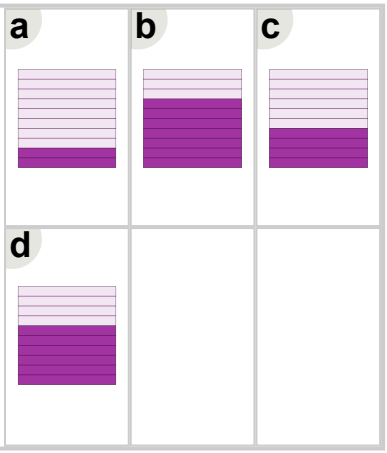

Which picture shows this fraction?

$$\frac{4}{10}$$

4

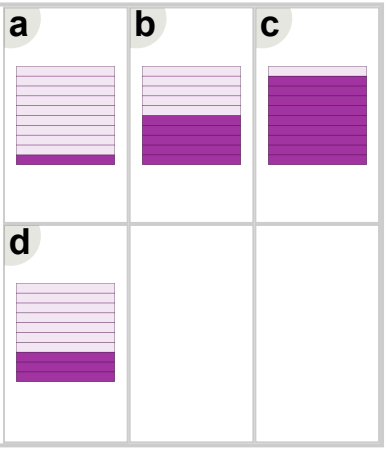

Which picture shows this fraction?

$$\frac{1}{10}$$

5

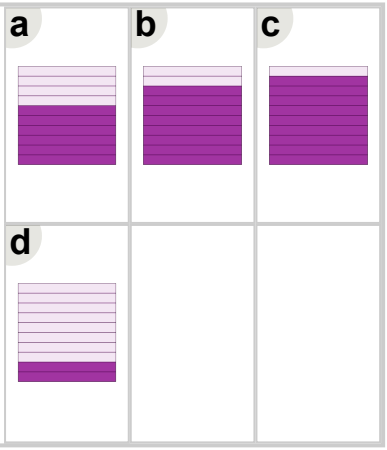

Which picture shows this fraction?

$$\frac{2}{10}$$

6

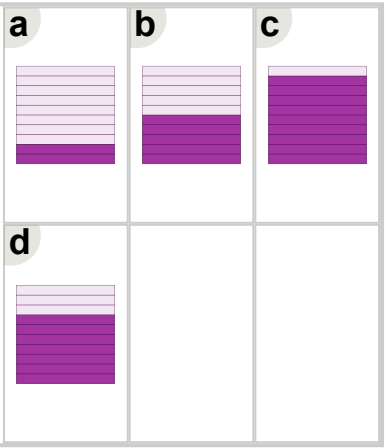

Which picture shows this fraction?

$$\frac{7}{10}$$

7

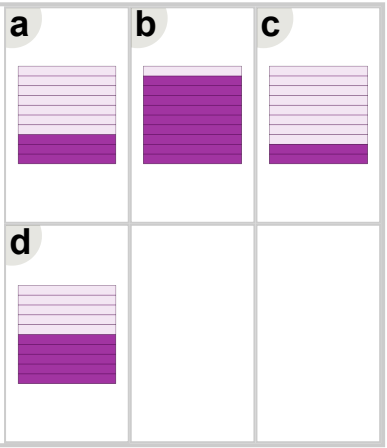

Which picture shows this fraction?

$$\frac{5}{10}$$

©Mobius Academy