Math worksheet on *'Factoring - Venn Diagrams - 3 Numbers - Populated Venn to LCM (Level 2)'*. Part of a broader unit on *'Factoring and Lowest Common Multiple - Practice'*

Learn online:

app.mobius.academy/math/units/factoring_and_lowest_common_multiple_practice/

1

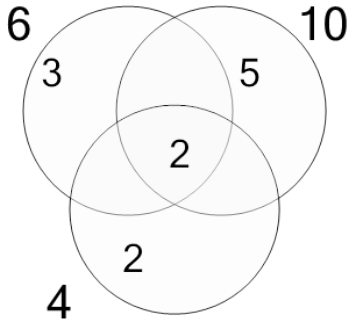

Use the factor diagram to find the lowest common multiple of these numbers

a 64	**b** 60	**c** 416
d 363	**e** 59	**f** 417

2

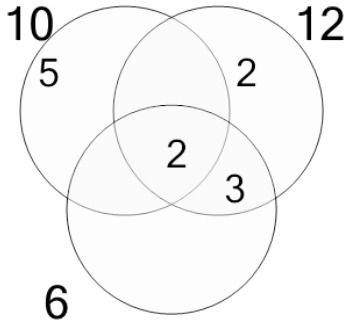

Use the factor diagram to find the lowest common multiple of these numbers

a 60	**b** 8	**c** 296
d 62	**e** 33	**f** 26

3

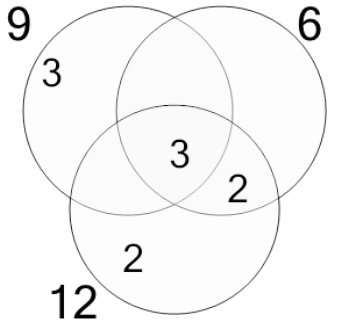

Use the factor diagram to find the lowest common multiple of these numbers

a 36	**b** 32	**c** 12
d 39	**e** 184	**f** 13

4

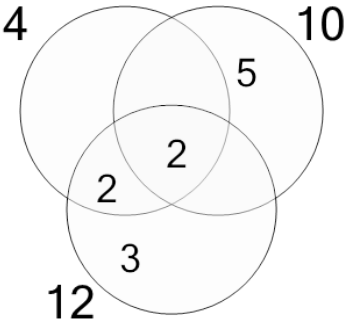

Use the factor diagram to find the lowest common multiple of these numbers

a 14	**b** 122	**c** 15
d 59	**e** 415	**f** 60

5

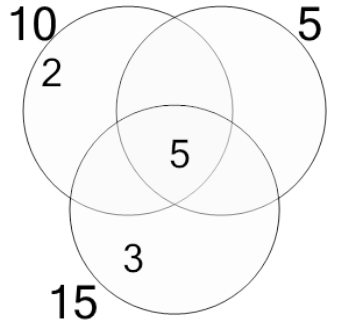

Use the factor diagram to find the lowest common multiple of these numbers

a 58	**b** 30	**c** 207
d 9	**e** 16	**f** 33

6

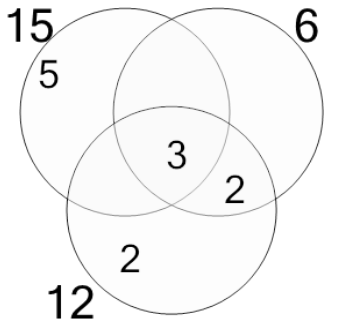

Use the factor diagram to find the lowest common multiple of these numbers

a 33	**b** 362	**c** 299
d 357	**e** 22	**f** 60

7

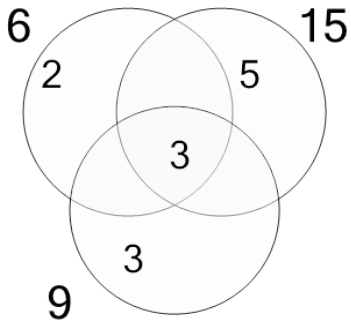

Use the factor diagram to find the lowest common multiple of these numbers

a 628	**b** 19	**c** 88
d 90	**e** 270	**f** 361

©Mobius Math Club