mobius

Math worksheet on *'Factoring - Venn Diagrams - 3 Numbers - Populated Venn without Center to GCF (Level 3)'*. Part of a broader unit on *'Factoring and Greatest Common Factor - Advanced'*

Learn online:

app.mobius.academy/math/units/factoring_and_greatest_common_factor_advanced/

1

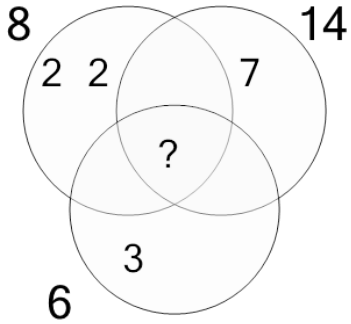

Complete the factor diagram and find the greatest common factor of these numbers

a 13	**b** 2	**c** 10
d 1	**e** 15	**f** 14

2

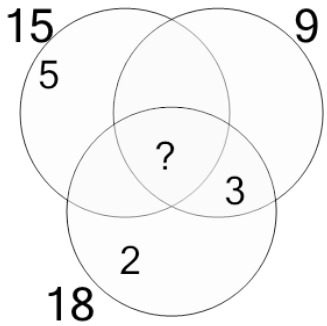

Complete the factor diagram and find the greatest common factor of these numbers

a 3	**b** 20	**c** 1
d 8	**e** 7	**f** 5

3

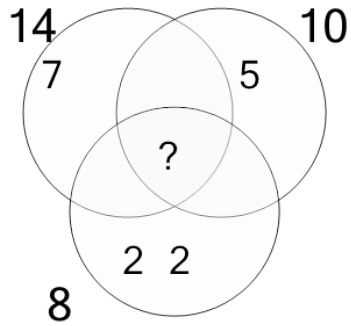

Complete the factor diagram and find the greatest common factor of these numbers

a 1	**b** 12	**c** 4
d 2	**e** 11	**f** 5

4

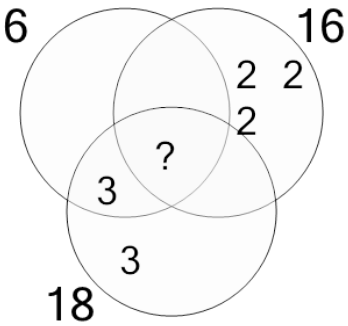

Complete the factor diagram and find the greatest common factor of these numbers

a 13	**b** 9	**c** 8
d 2	**e** 3	**f** 4

5

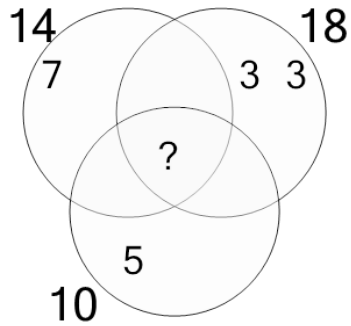

Complete the factor diagram and find the greatest common factor of these numbers

a 4	**b** 2	**c** 1
d 9	**e** 11	**f** 3

6

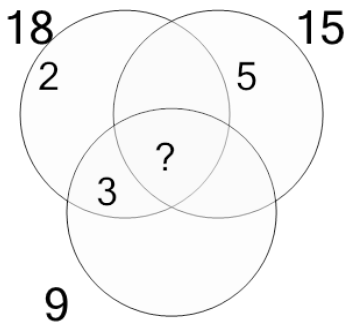

Complete the factor diagram and find the greatest common factor of these numbers

a 3	**b** 2	**c** 1
d 16	**e** 15	**f** 14

7

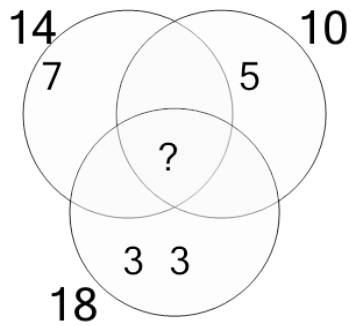

Complete the factor diagram and find the greatest common factor of these numbers

a 6	**b** 10	**c** 1
d 2	**e** 3	**f** 4

©Mobius Math Club