Math worksheet on *'Factoring - Venn Diagrams - 3 Numbers - Populated Venn without Unique to LCM (Level 1)'*. Part of a broader unit on *'Factoring and Lowest Common Multiple - Practice'*

Learn online:

app.mobius.academy/math/units/factoring_and_lowest_common_multiple_practice/

1

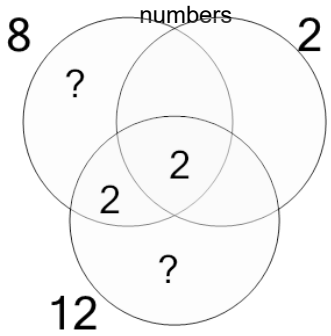

Complete the factor diagram and use it to find lowest common multiple of these numbers

a	b	c
24	16	14
d	**e**	**f**
10	46	20

2

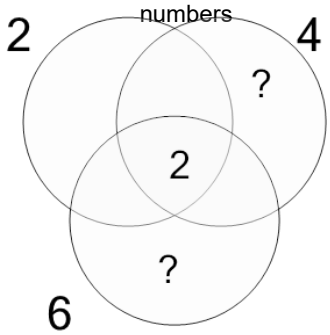

Complete the factor diagram and use it to find lowest common multiple of these numbers

a	b	c
14	6	31
d	**e**	**f**
12	63	52

3

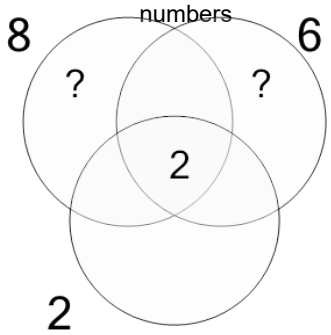

Complete the factor diagram and use it to find lowest common multiple of these numbers

a	b	c
27	12	24
d	**e**	**f**
26	6	8

4

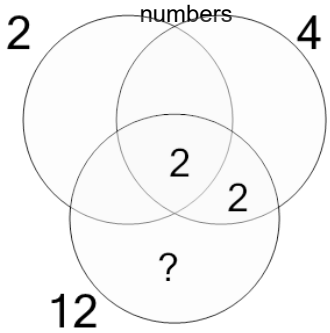

Complete the factor diagram and use it to find lowest common multiple of these numbers

a	b	c
8	21	12
d	**e**	**f**
9	7	1

5

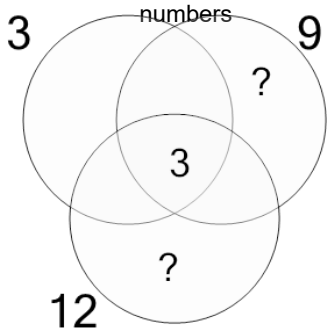

Complete the factor diagram and use it to find lowest common multiple of these numbers

a	b	c
182	33	36
d	**e**	**f**
19	111	184

6

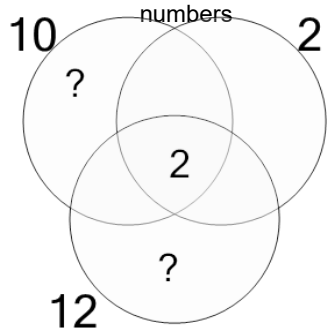

Complete the factor diagram and use it to find lowest common multiple of these numbers

a	b	c
30	60	244
d	**e**	**f**
183	28	32

7

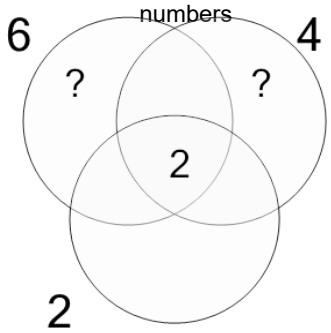

Complete the factor diagram and use it to find lowest common multiple of these numbers

a	b	c
4	11	12
d	**e**	**f**
47	2	67

©Mobius Math Club