Math worksheet on *'Fraction Equal Parts - How Many Equal Parts (Level 1)'*. Part of a broader unit on *'Fraction Foundations - Intro'*

Learn online: app.mobius.academy/math/units/fractions_foundations_intro/

1

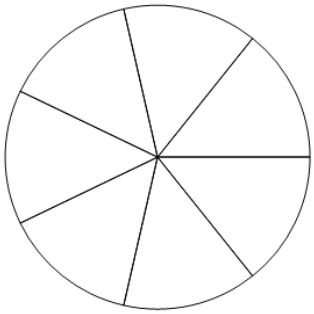

How many equal parts is this circle divided into?

a	b	c
7	2	3
d		
9		

2

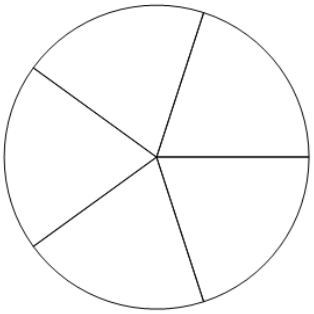

How many equal parts is this circle divided into?

a	b	c
5	1	2
d		
3		

3

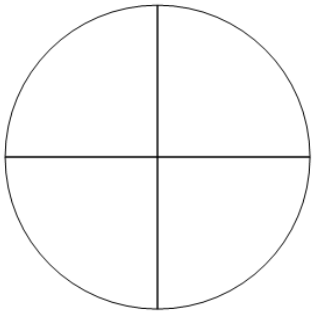

How many equal parts is this circle divided into?

a	b	c
4	2	1
d		
7		

4

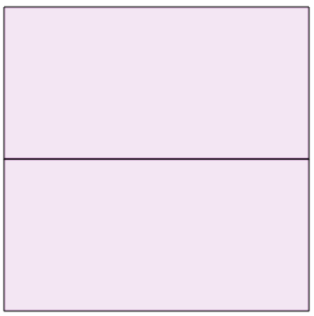

How many equal parts is this rectangle divided into?

a	b	c
2	5	6
d		
4		

5

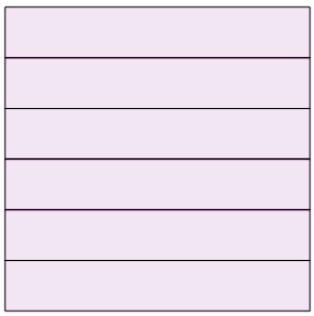

How many equal parts is this rectangle divided into?

a	b	c
6	2	4
d		
9		

6

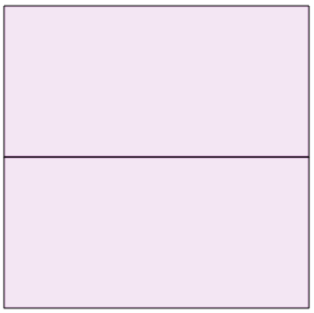

How many equal parts is this rectangle divided into?

a	b	c
2	4	6
d		
5		

7

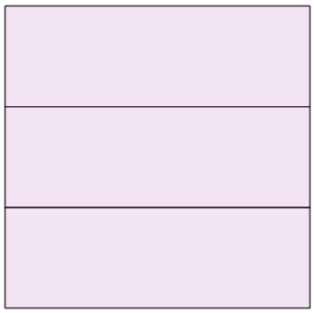

How many equal parts is this rectangle divided into?

a	b	c
3	7	1
d		
6		

©Mobius Math Club