Math worksheet on *'Fraction Equal Parts - Is This X Equal Parts (Equal Only) (Level 1)'*. Part of a broader unit on *'Fraction Foundations - Intro'*

Learn online: app.mobius.academy/math/units/fractions_foundations_intro/

1

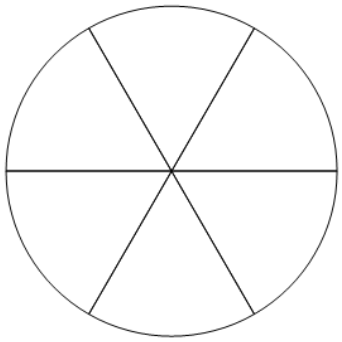

Is this circle divided into 6 equal parts?

a Yes **b** No

2

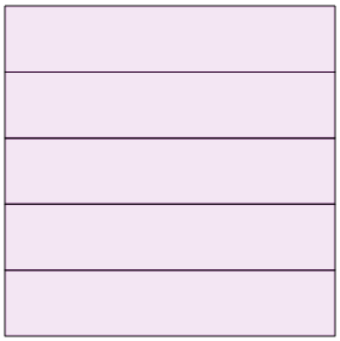

Is this rectangle divided into 5 equal parts?

a Yes **b** No

3

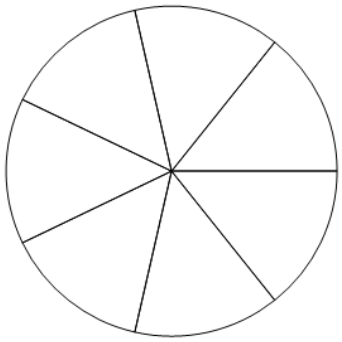

Is this circle divided into 7 equal parts?

a Yes **b** No

4

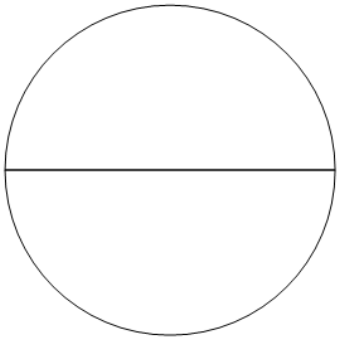

Is this circle divided into 2 equal parts?

a Yes **b** No

5

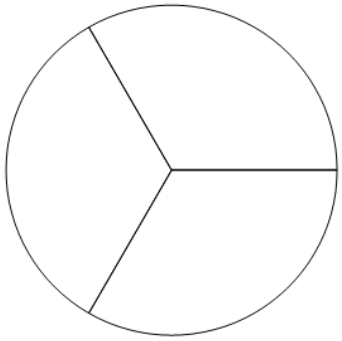

Is this circle divided into 3 equal parts?

a Yes **b** No

6

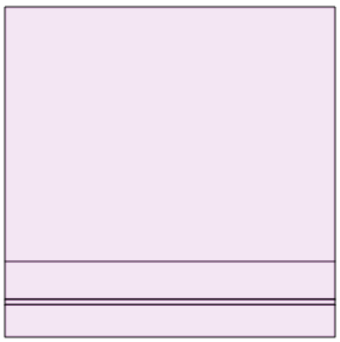

Is this rectangle divided into 6 equal parts?

a Yes **b** No

7

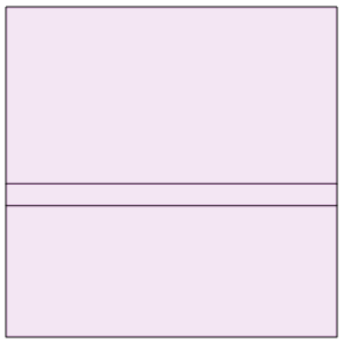

Is this rectangle divided into 3 equal parts?

a Yes **b** No

©Mobius Math Club