Math worksheet on *'Fraction Equal Parts - Which Has Equal Parts - Different Shape (Level 1)'*. Part of a broader unit on *'Fraction Foundations - Intro'*

Learn online: app.mobius.academy/math/units/fractions_foundations_intro/

1

Which of these shapes is divided into equal parts?

a

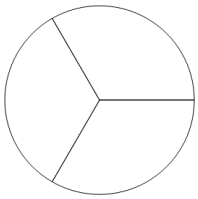

b

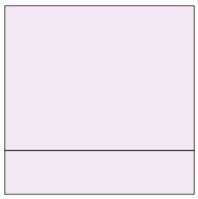

2

Which of these shapes is divided into equal parts?

a

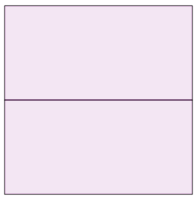

b

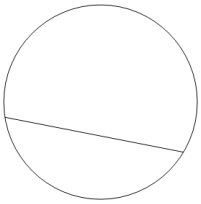

3

Which of these shapes is divided into equal parts?

a

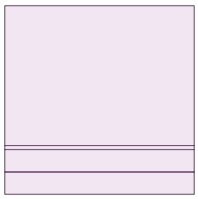

b

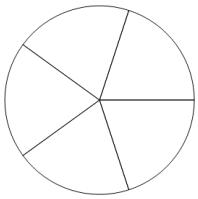

4

Which of these shapes is divided into equal parts?

a

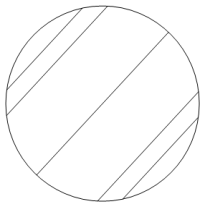

b

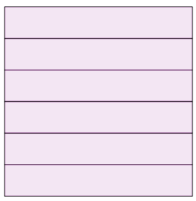

5

Which of these shapes is divided into equal parts?

a

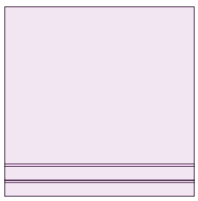

b

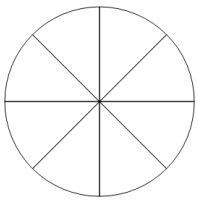

6

Which of these shapes is divided into equal parts?

a

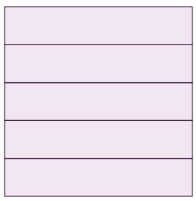

b

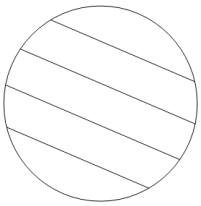

7

Which of these shapes is divided into equal parts?

a

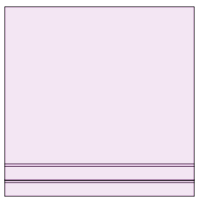

b

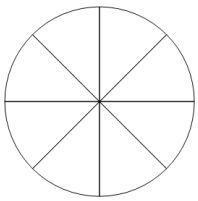

©Mobius Math Club