mobius

Math worksheet on *'Fraction Equal Parts - Which Has X Equal Parts - Same Shape (Level 1)'*. Part of a broader unit on *'Fraction Foundations - Intro'*

Learn online: app.mobius.academy/math/units/fractions_foundations_intro/

1 Which of these shapes is divided into 6 equal parts? 6

a

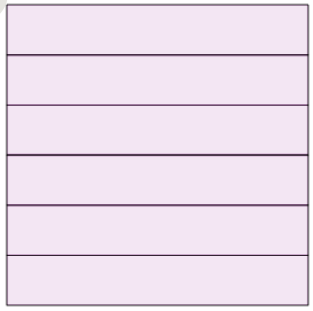

b

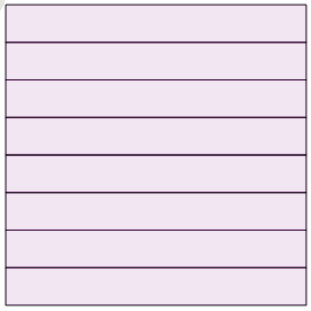

2 Which of these shapes is divided into 5 equal parts? 5

a

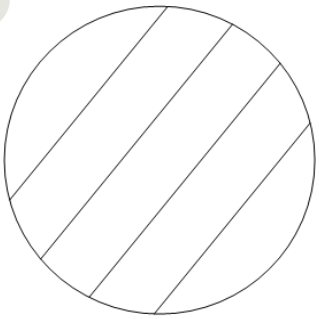

b

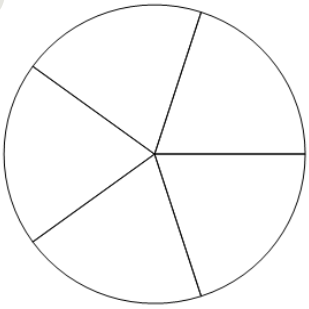

3 Which of these shapes is divided into 3 equal parts? 3

a

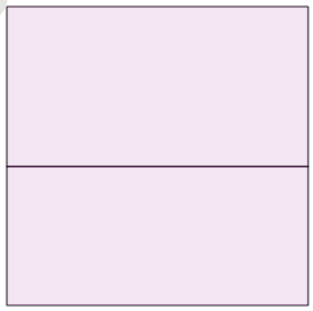

b

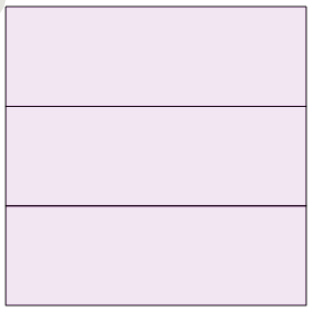

4 Which of these shapes is divided into 4 equal parts? 4

a

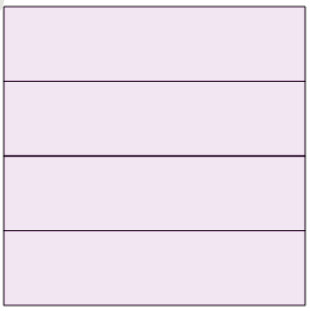

b

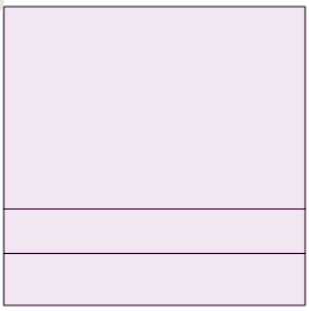

5 Which of these shapes is divided into 2 equal parts? 2

a

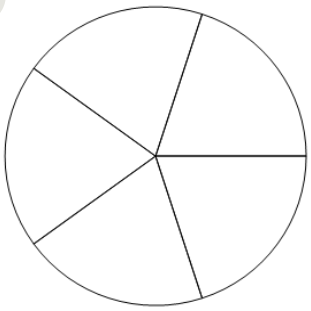

b

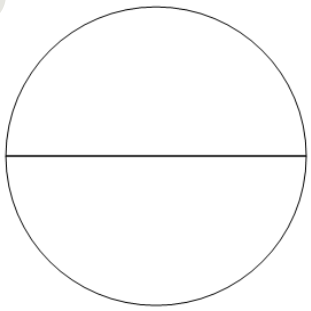

6 Which of these shapes is divided into 7 equal parts? 7

a

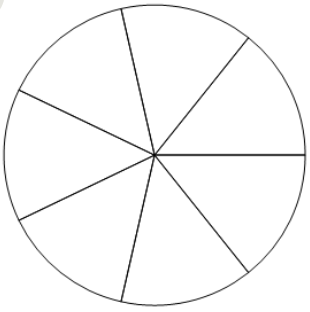

b

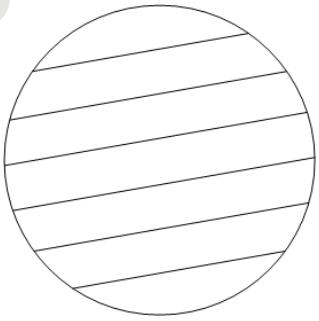

7 Which of these shapes is divided into 8 equal parts? 8

a

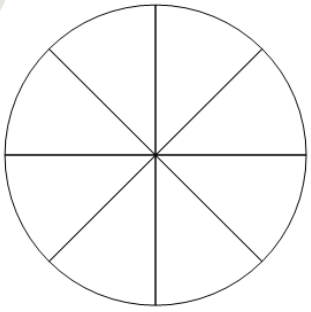

b

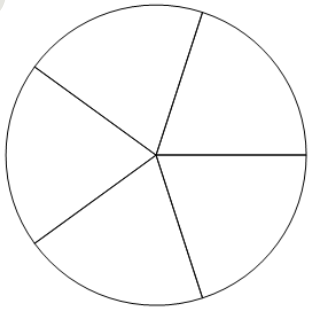

©Mobius Math Club