mobius

Math worksheet on *'Fraction Multiplication - Simple by Whole Concept Intro - Equation to Picture (Level 3)'*. Part of a broader unit on *'Fraction Multiplication - Intro'*

Learn online: app.mobius.academy/math/units/fractions_multiplication_intro/

1

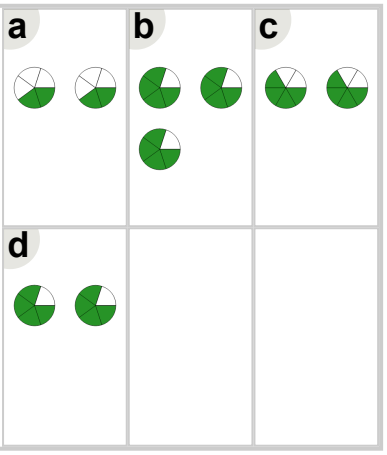

Which picture shows this fraction multiplication?

$$\frac{4}{5} \times 2$$

2

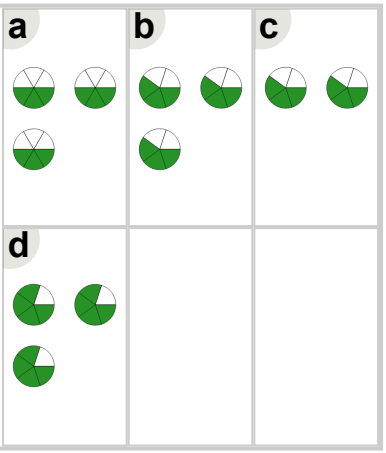

Which picture shows this fraction multiplication?

$$\frac{3}{5} \times 3$$

3

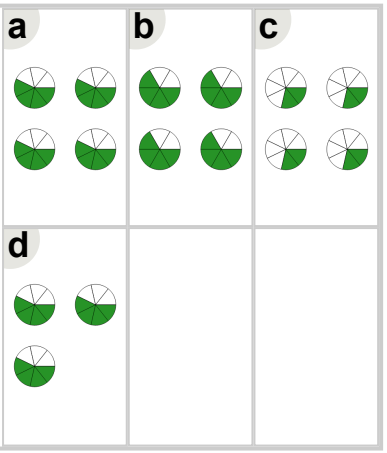

Which picture shows this fraction multiplication?

$$\frac{4}{7} \times 4$$

4

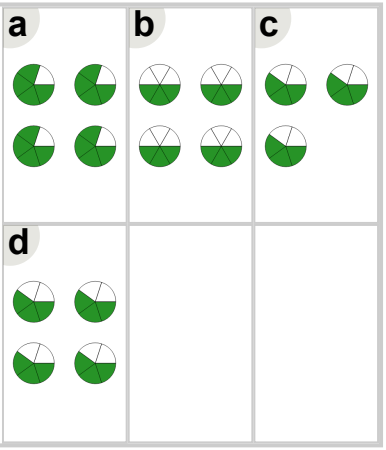

Which picture shows this fraction multiplication?

$$\frac{3}{5} \times 4$$

5

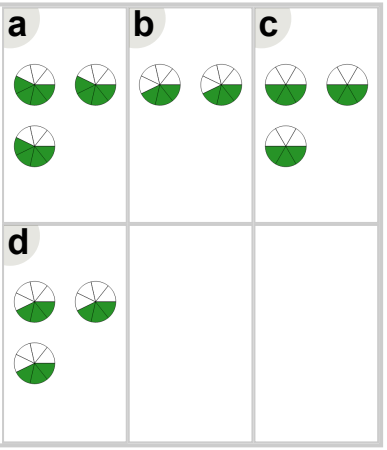

Which picture shows this fraction multiplication?

$$\frac{3}{7} \times 3$$

6

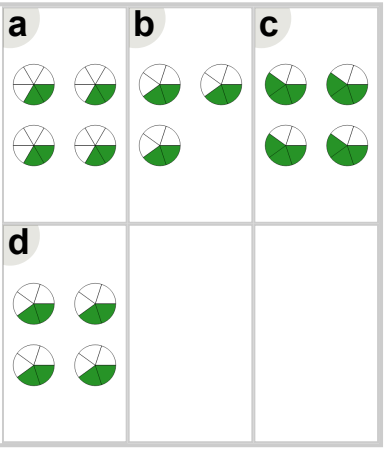

Which picture shows this fraction multiplication?

$$\frac{2}{5} \times 4$$

7

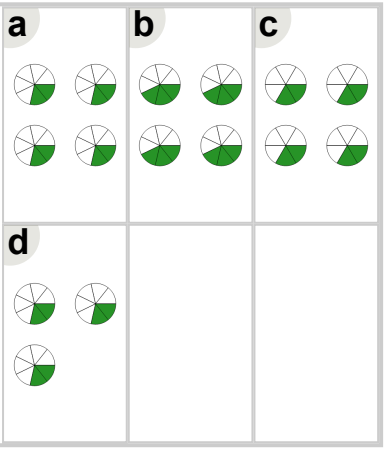

Which picture shows this fraction multiplication?

$$\frac{2}{7} \times 4$$