Mobius Math Academy Name:_____

Math worksheet on *'Fraction Naming - Denominator Number to Empty Image (Level 2)'*. Part of a broader unit on *'Fraction Foundations - Intro'*

Learn online: app.mobius.academy/math/units/fractions_foundations_intro/

1 Which image shows a fraction in 8 parts?

8

a

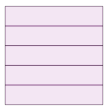

b

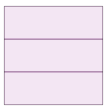

c

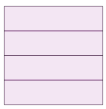

d

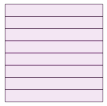

2 Which image shows a fraction in 6 parts?

6

a

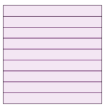

b

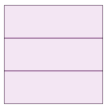

c

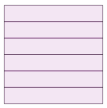

d

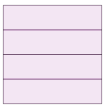

3 Which image shows a fraction in 2 parts?

2

a

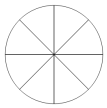

b

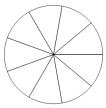

c

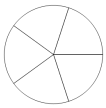

d

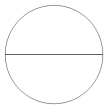

4 Which image shows a fraction in 4 parts?

4

a

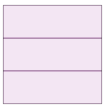

b

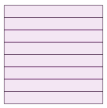

c

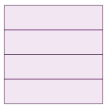

d

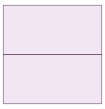

5 Which image shows a fraction in 5 parts?

5

a

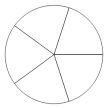

b

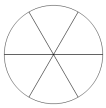

c

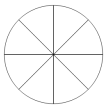

d

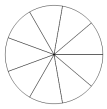

6 Which image shows a fraction in 3 parts?

3

a

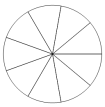

b

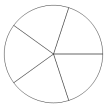

c

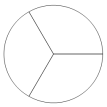

d

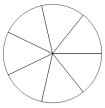

7 Which image shows a fraction in 7 parts?

7

a

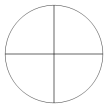

b

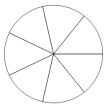

c

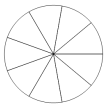

d

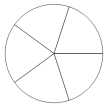