Mobius Math Club Name:_____

Math worksheet on *'Fraction Concept Intro - Picture to Wholes, Mixed Fraction (Level 1)'*. Part of a broader unit on *'Fraction Foundations - Practice'*

Learn online: app.mobius.academy/math/units/fractions_foundations_practice/

1

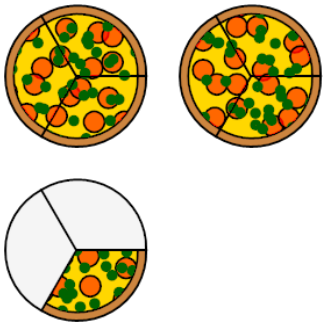

How many whole pizzas are there?

a	b	c
5	2	4
d		
6		

2

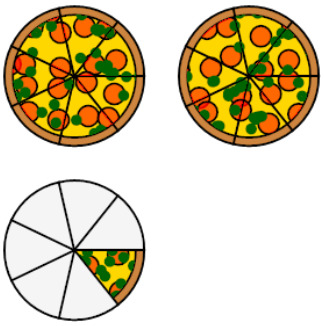

How many whole pizzas are there?

a	b	c
6	4	2
d		
0		

3

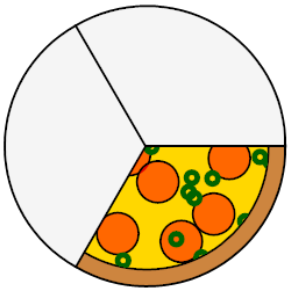

How many whole pizzas are there?

a	b	c
0	5	2
d		
4		

4

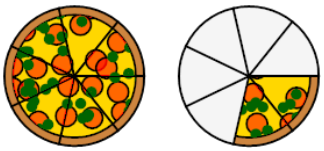

How many whole pizzas are there?

a	b	c
1	3	5

5

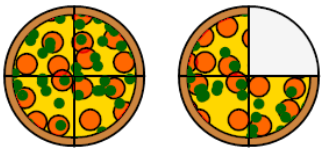

How many whole pizzas are there?

a	b	c
4	5	3
d		
1		

6

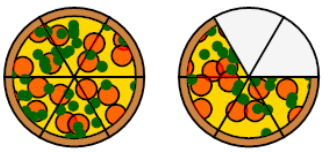

How many whole pizzas are there?

a	b	c
1	5	3

7

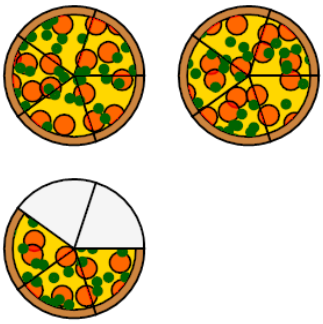

How many whole pizzas are there?

a	b	c
6	4	0
d		
2		

©Mobius Math Club