Math worksheet on *'Circles - Rule to Find Radius from Diameter - Simple (Level 2)'*. Part of a broader unit on *'Geometry Basics - Advanced'*

Learn online: app.mobius.academy/math/units/geometry_basics_advanced/

1

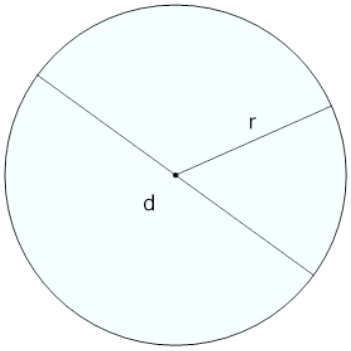

If 'd' is the diameter, what is the radius 'r'?

a	r is half of d
b	r and d add to 360
c	Nothing, r and d are not
d	r and d add to 90
e	r is twice d
f	r and d add to 180

2

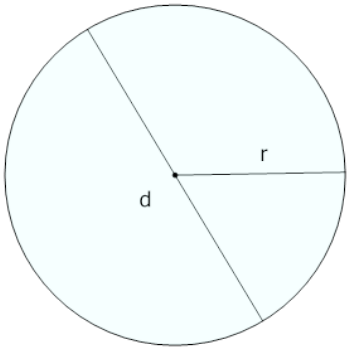

If 'd' is the diameter, what is the radius 'r'?

a	Nothing, r and d are not
b	r and d add to 90
c	r and d add to 180
d	r is twice d
e	r is half of d
f	r is the same as d

3

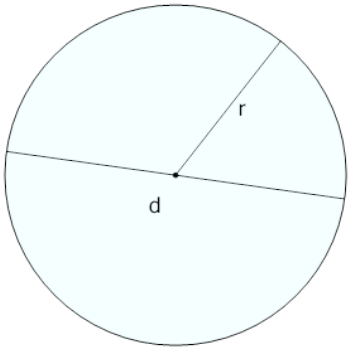

If 'd' is the diameter, what is the radius 'r'?

a	Nothing, r and d are not
b	r is half of d
c	r and d add to 90
d	r and d add to 180
e	r is twice d
f	r and d add to 360

4

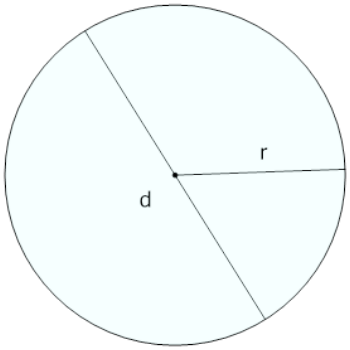

If 'd' is the diameter, what is the radius 'r'?

a	Nothing, r and d are not
b	r is twice d
c	r and d add to 90
d	r and d add to 360
e	r and d add to 180
f	r is half of d

5

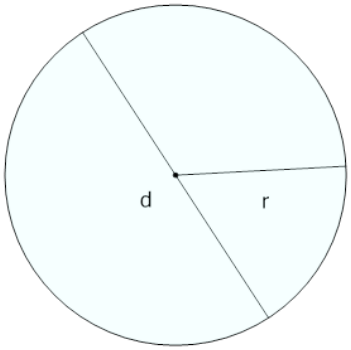

If 'd' is the diameter, what is the radius 'r'?

a	r is the same as d
b	r is half of d
c	r and d add to 90
d	Nothing, r and d are not
e	r and d add to 360
f	r and d add to 180

6

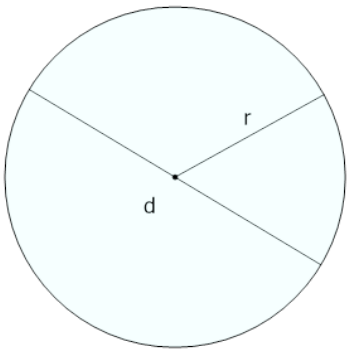

If 'd' is the diameter, what is the radius 'r'?

a	r is half of d
b	r and d add to 180
c	r is twice d
d	Nothing, r and d are not
e	r and d add to 90
f	r is the same as d

7

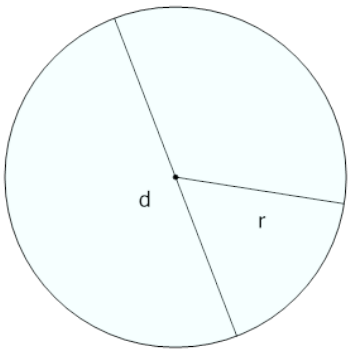

If 'd' is the diameter, what is the radius 'r'?

a	r and d add to 180
b	r is the same as d
c	r is twice d
d	r and d add to 360
e	r is half of d
f	Nothing, r and d are not

©Mobius Math Club